Number Work

Activity Book II - Senior Nursery

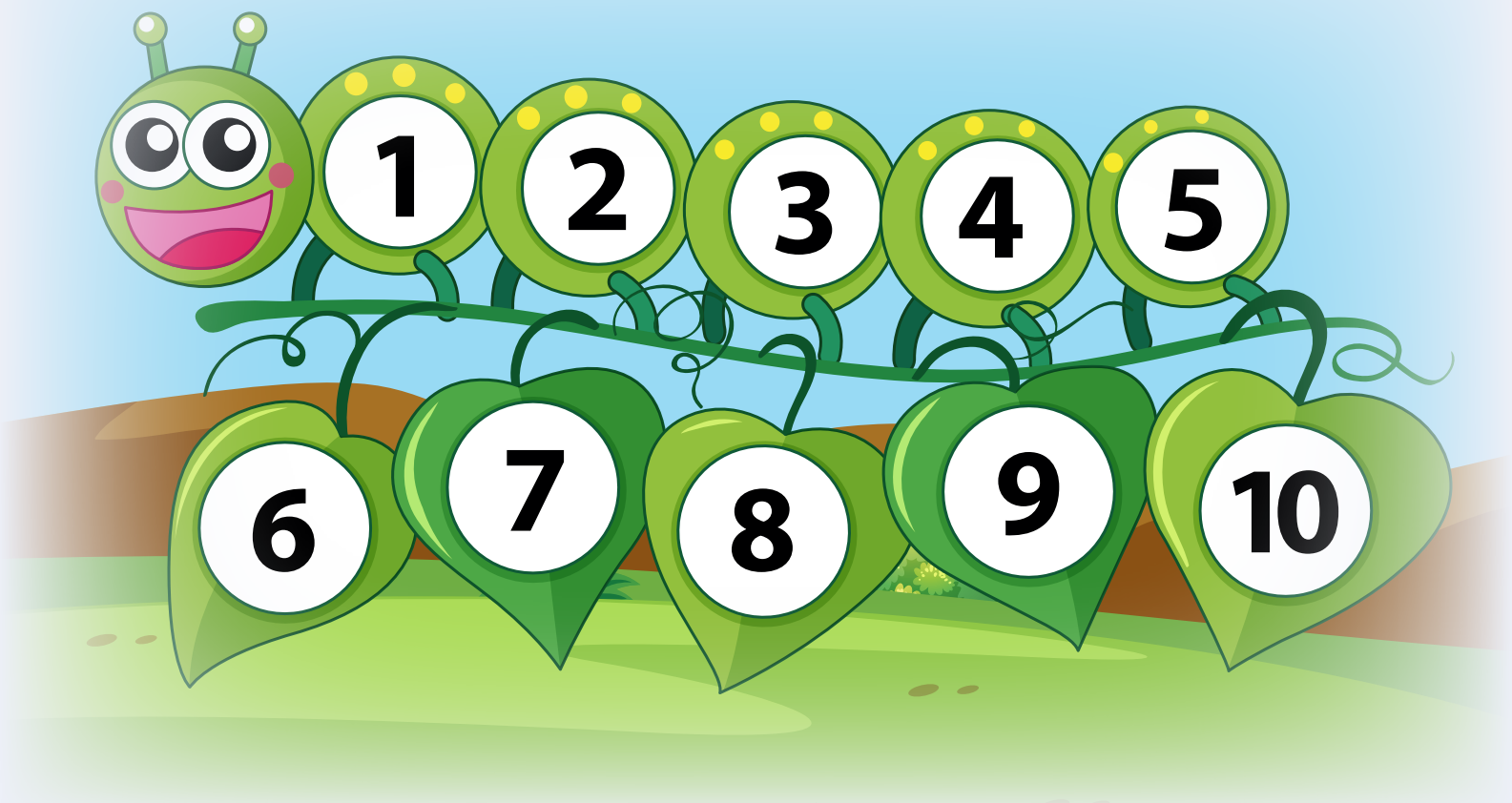

This book belongs to

Name : .....

Class : ..... Sec :.....

This book has been prepared by the Nursery team of the DAV Group of Schools, Chennai (managed by the Tamil Nadu Arya Samaj Educational Society). The book focuses on the Indian cultural heritage and promotes the spirit of patriotism amongst the tiny tots.

This is the first version of the book and could contain not only omissions, but also areas of improvement. We request the reader to excuse us for the omissions, but please do bring to our notice any feedback for correction and improvement in subsequent versions. We will remain grateful to you for your support and feedback. You can write to 'Tamilnadu Arya Samaj Educational Society' 212–213, Avvai Shanmugam Salai, Gopalapuram, Chennai – 600 086 or email to publications@davchennai.org. You may also write to us to seek permission to print all or only certain chapters of the book.

Published for DAV Group of Schools, Chennai by *Creative Workshop*, Flat I • ARISTO • #9, 2nd Street, Gopalapuram, Chennai 600 086

Count, write and match

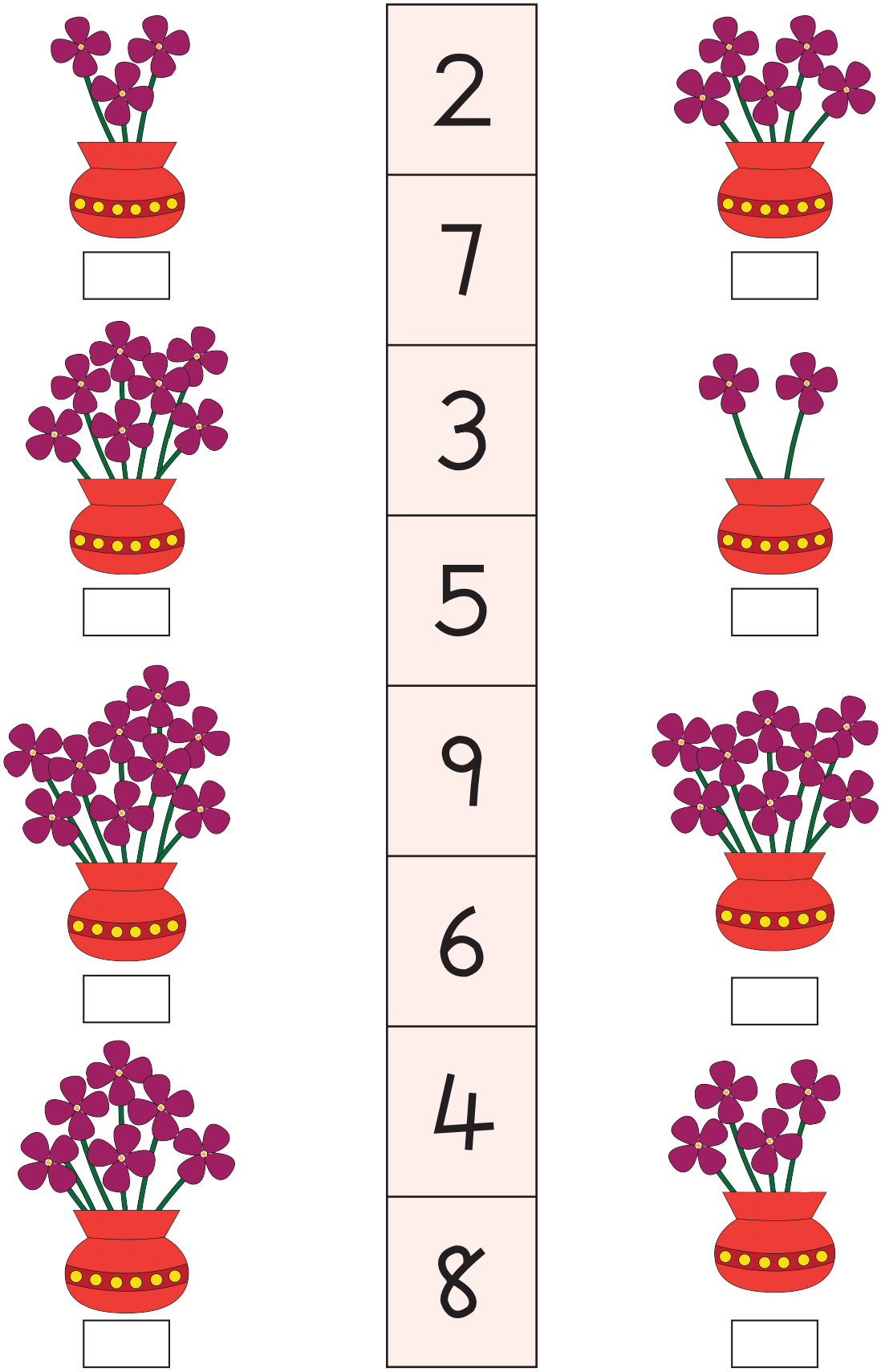

Write ‘b’ for big picture, ‘s’ for small and ‘m’ for medium

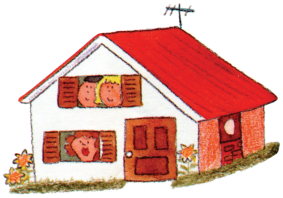

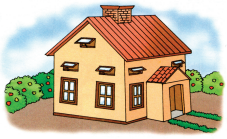

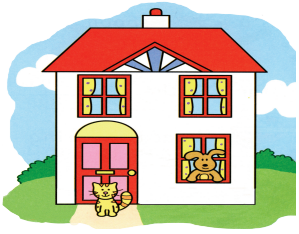

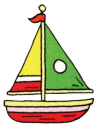

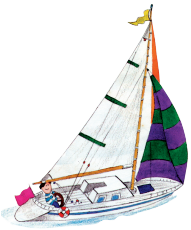

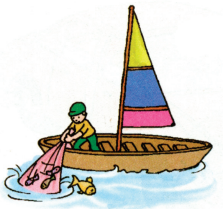

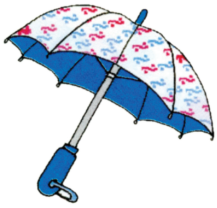

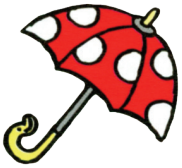

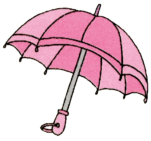

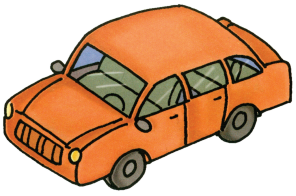

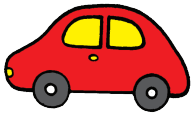

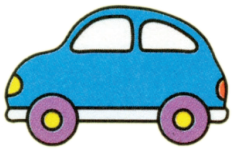

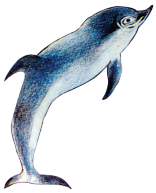

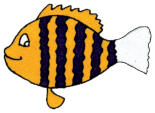

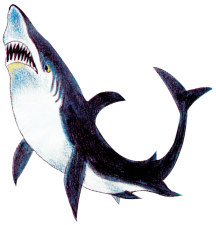

Colour the picture according to the given colour code

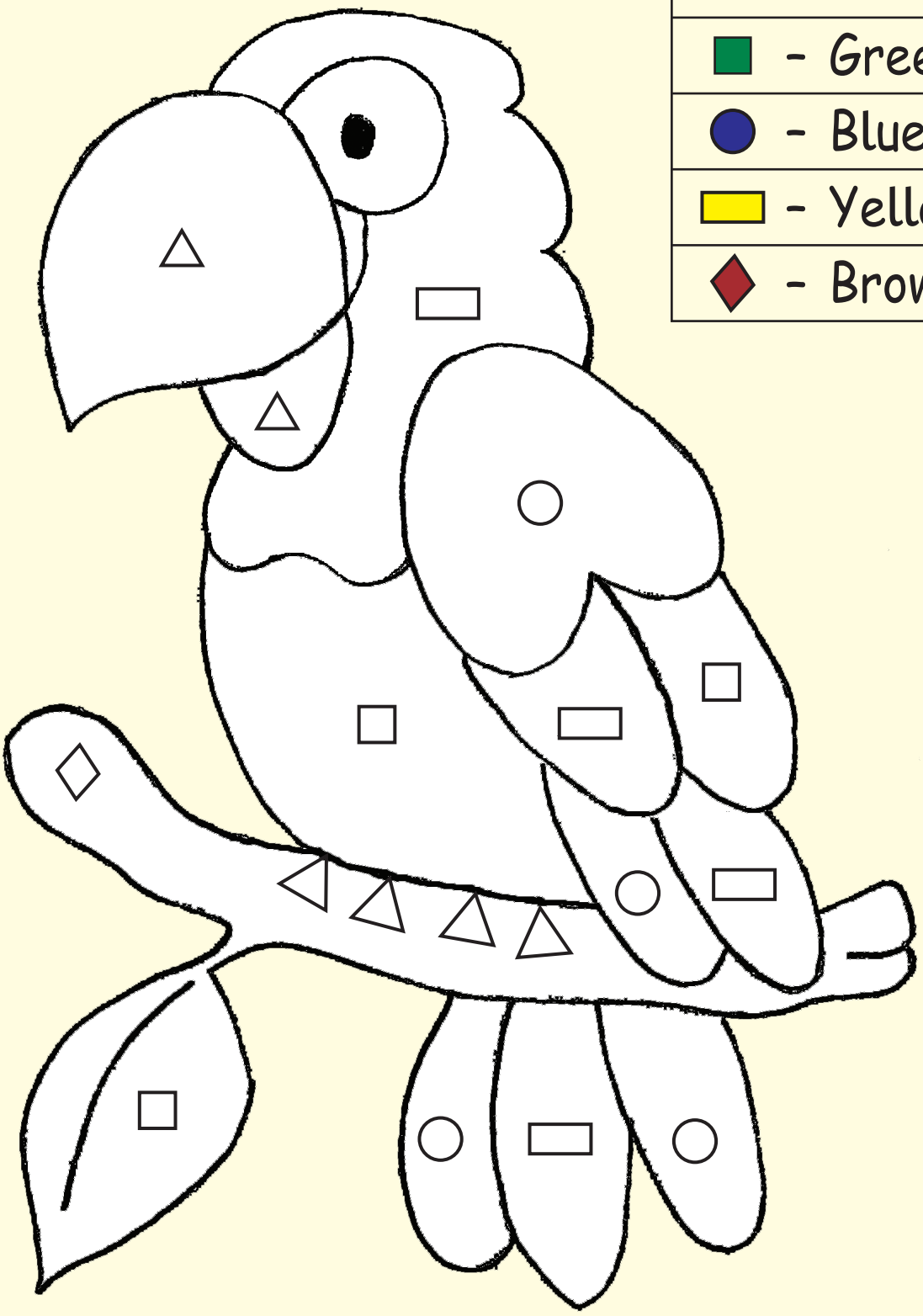

▲	- Red
■	- Green
●	- Blue
▭	- Yellow
◆	- Brown

Count and write

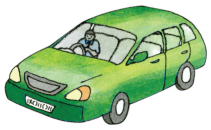

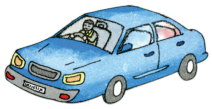

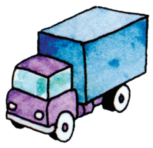

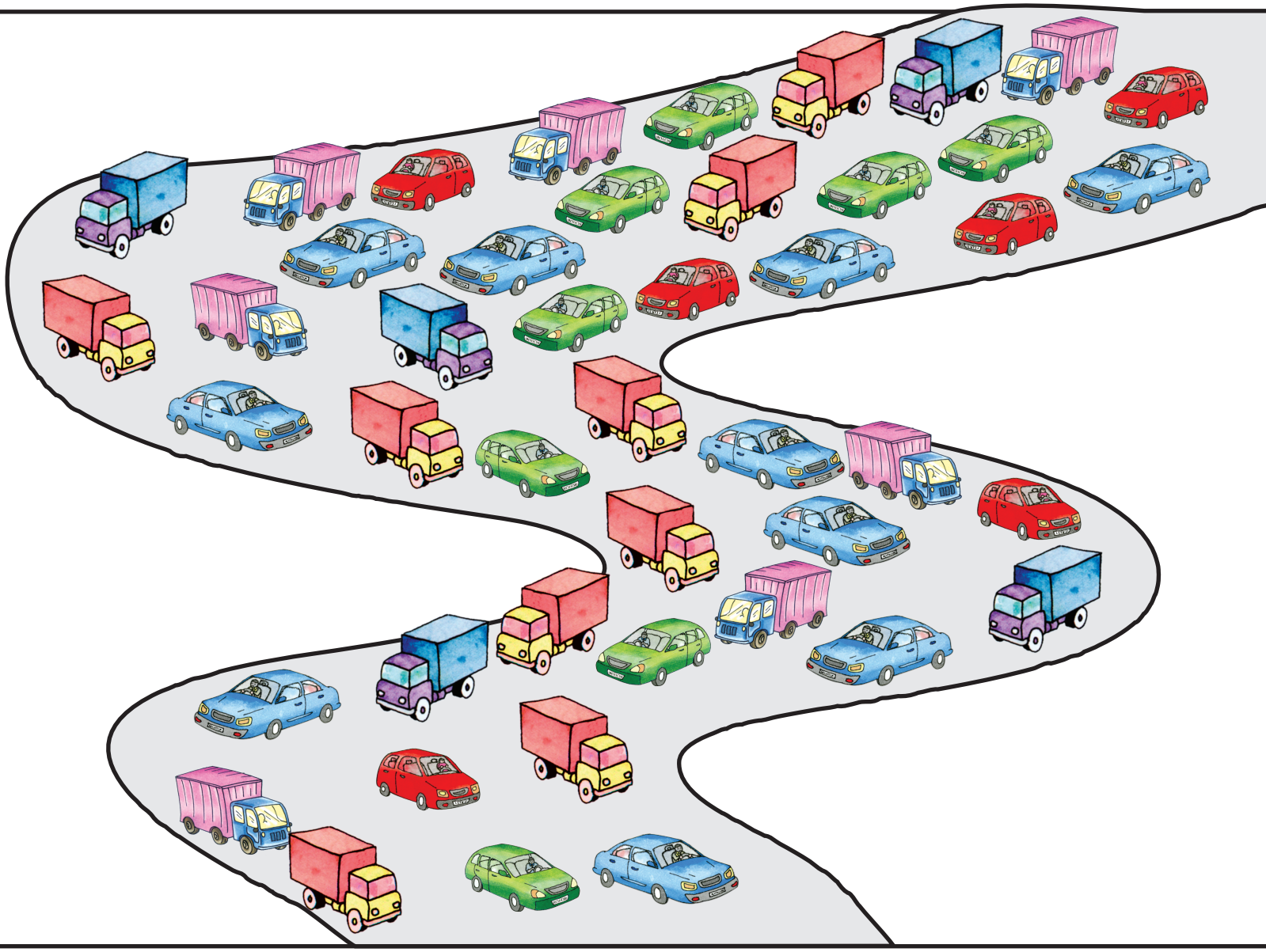

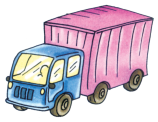

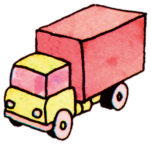

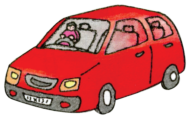

Draw coins ₹1 for the given amount

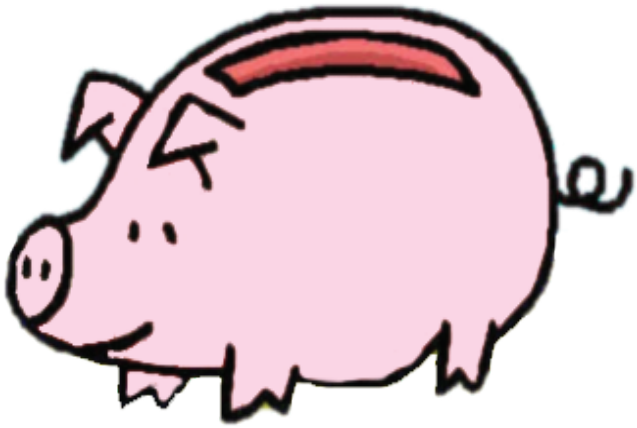

₹5

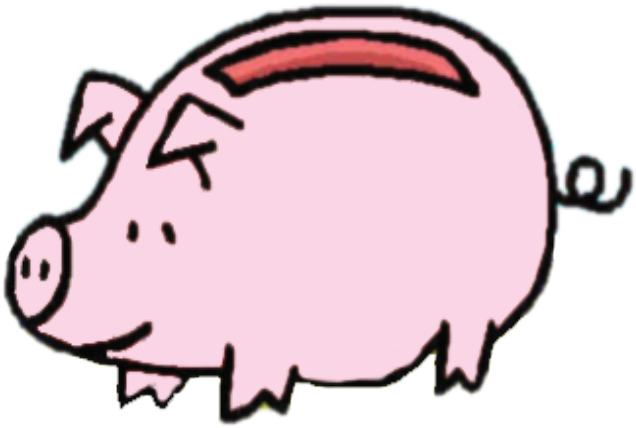

₹9

Circle the one which has more coins

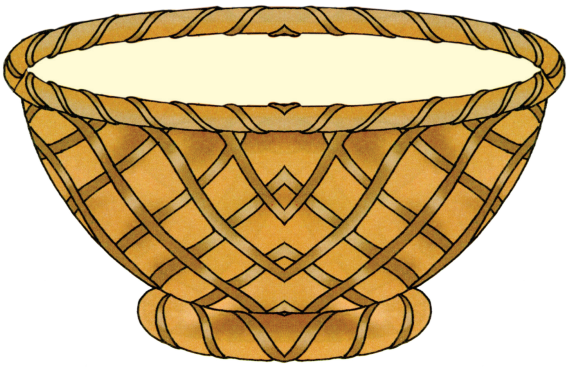

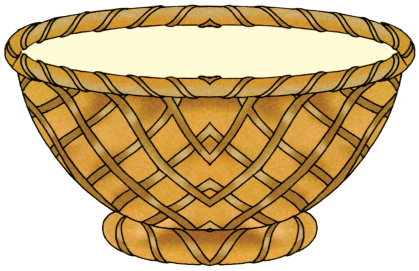

Draw fruits in both the baskets

Circle the one which has more fruits

More or less – number in order

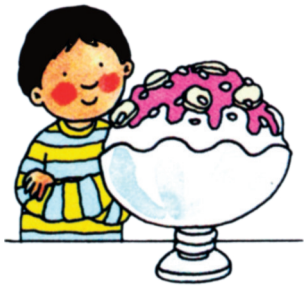

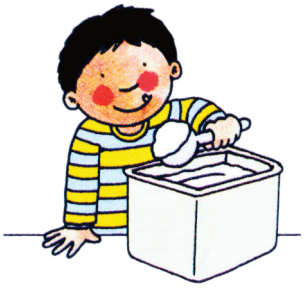

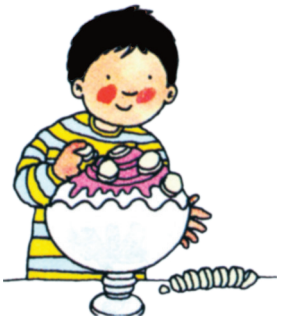

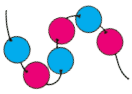

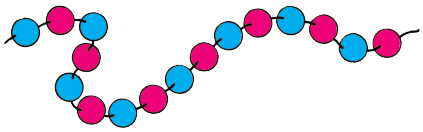

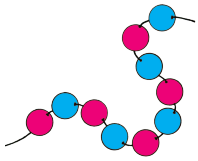

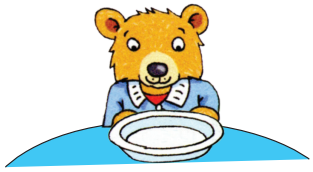

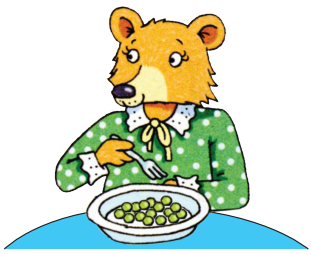

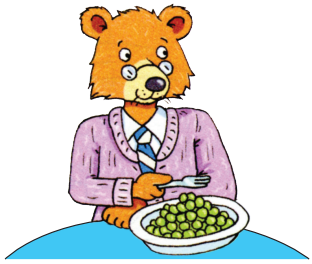

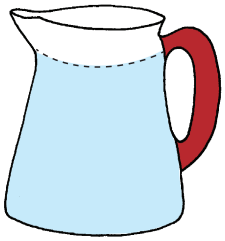

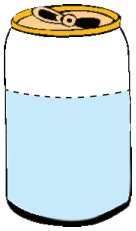

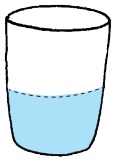

Draw tall objects

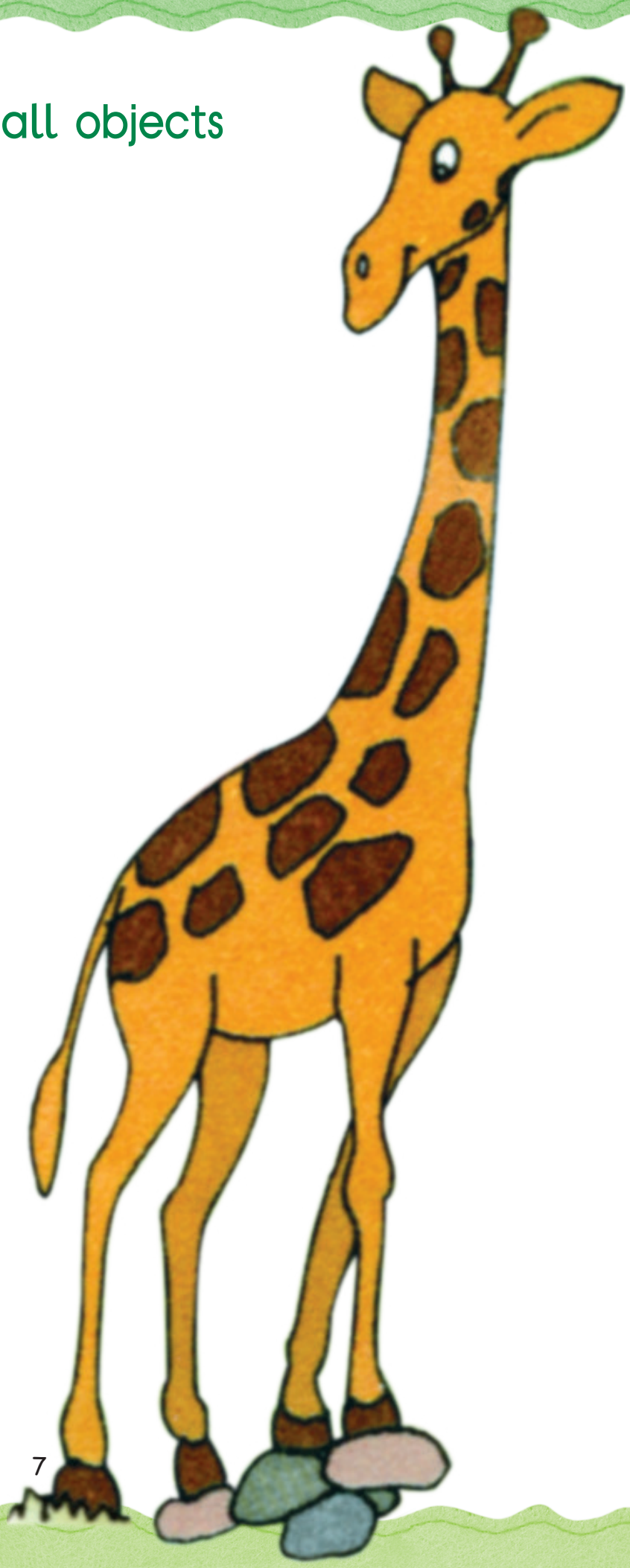

Compare the size and match

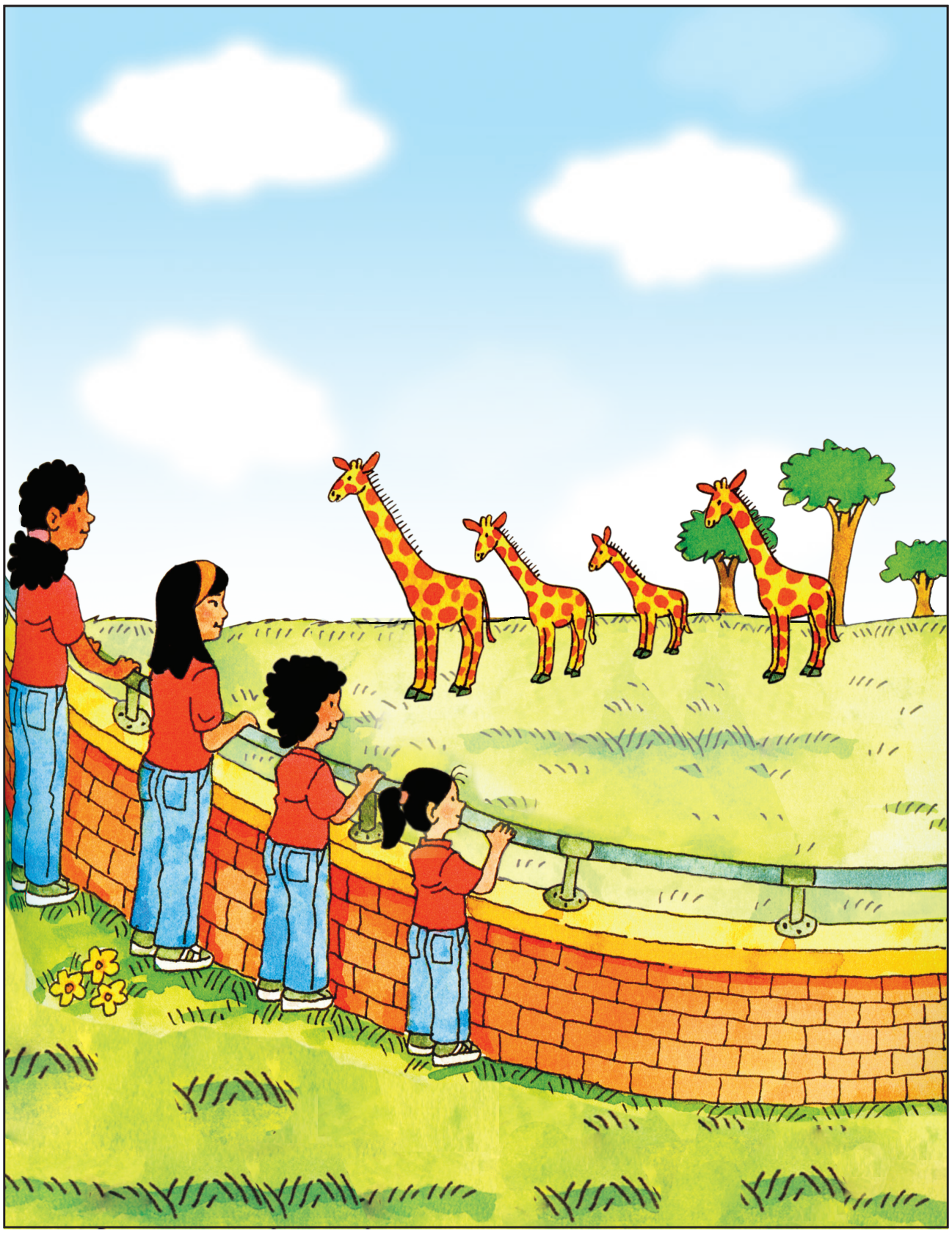

Circle the short objects

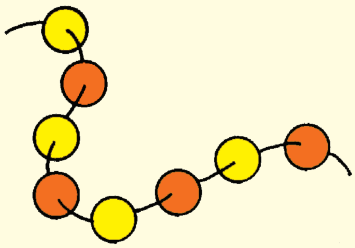

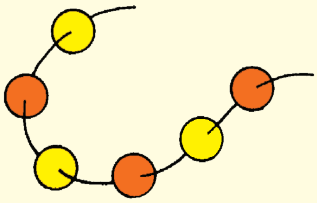

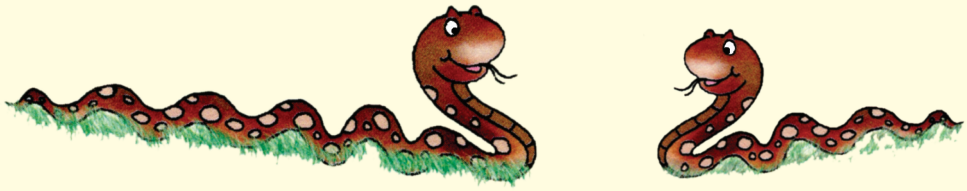

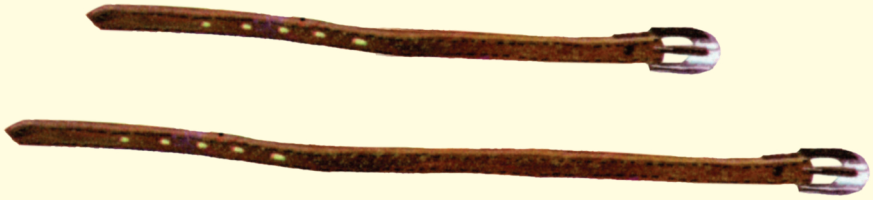

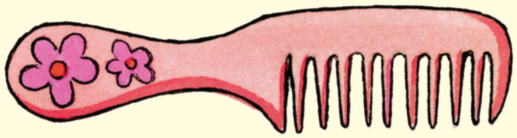

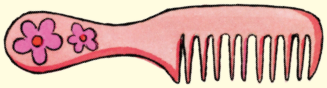

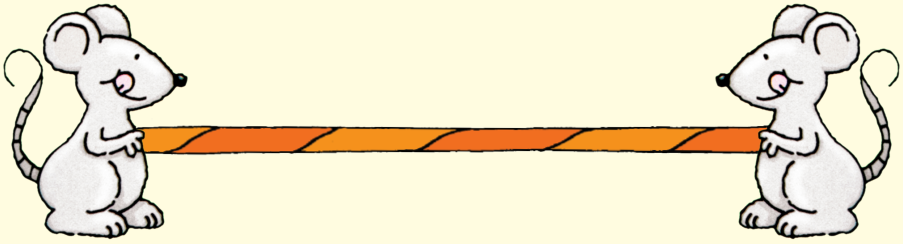

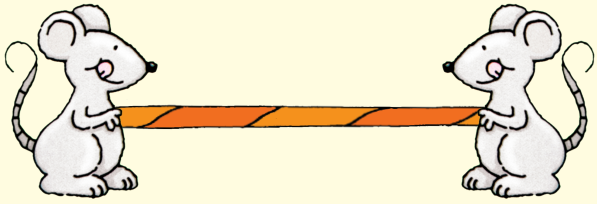

Circle the object that is divided into equal parts

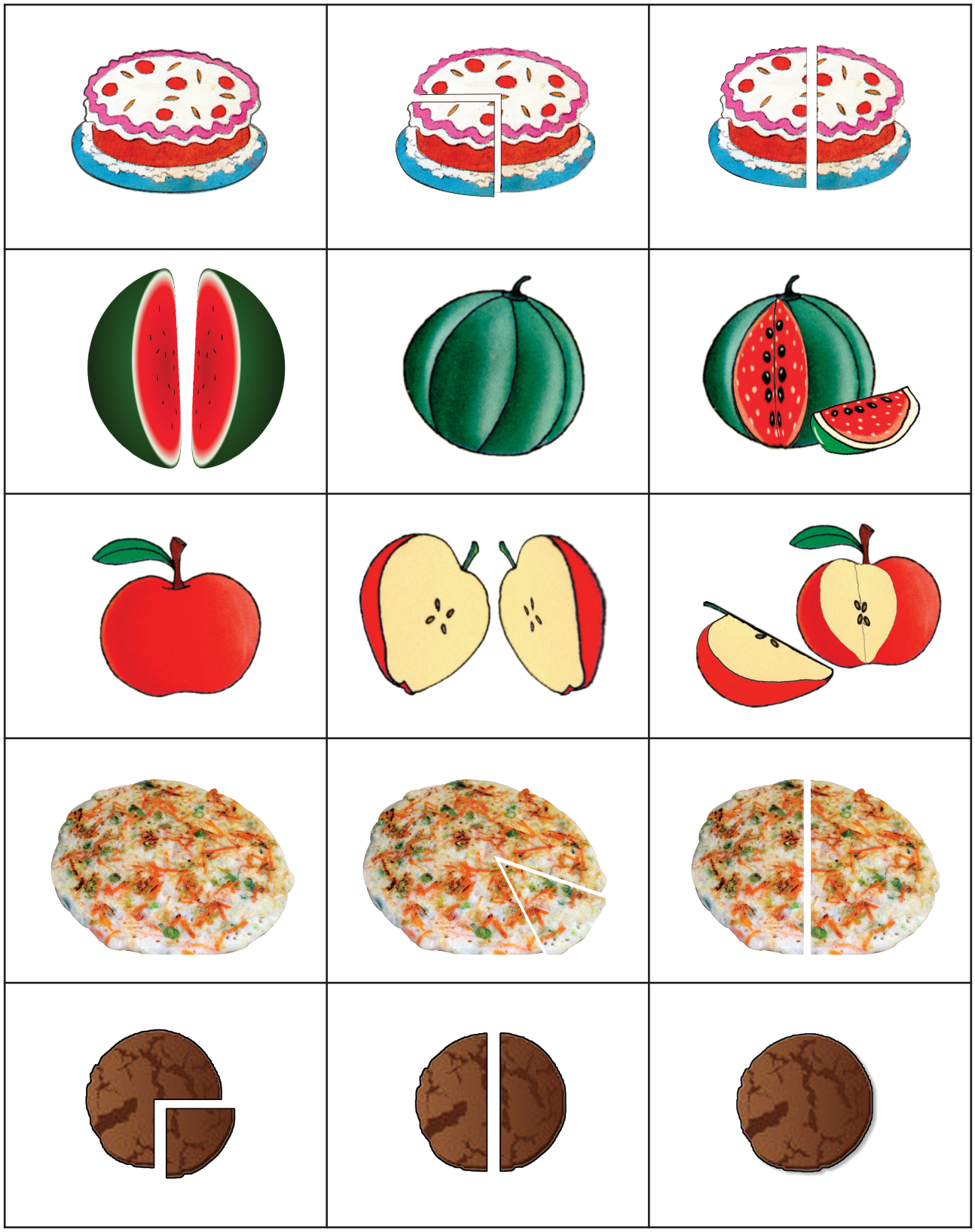

Draw yourself

as a baby

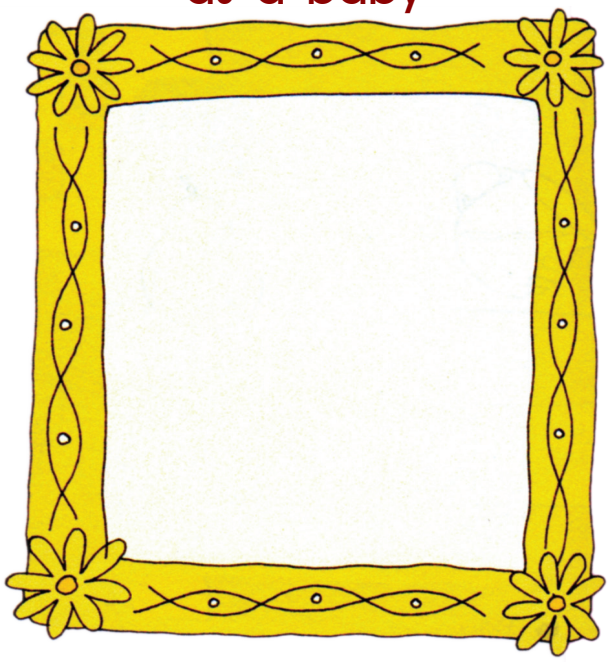

as a child

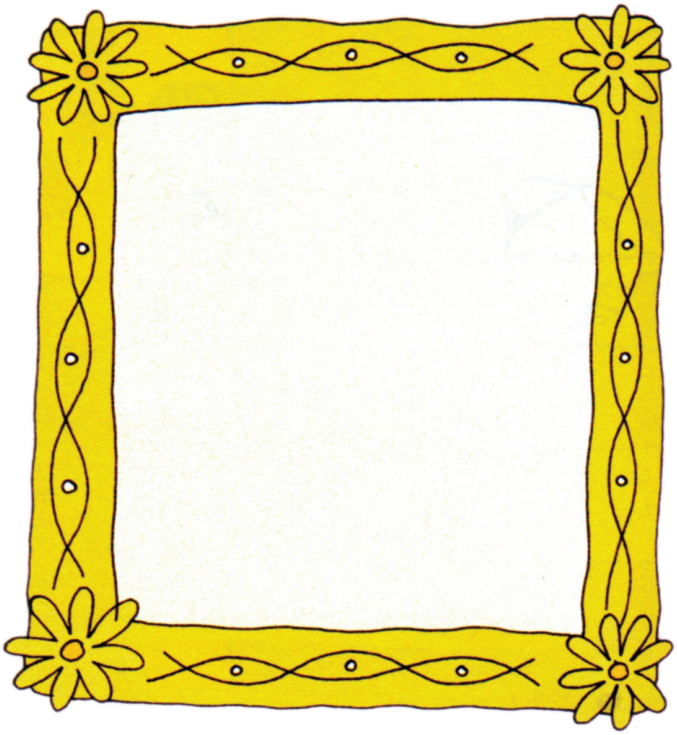

as a grown up

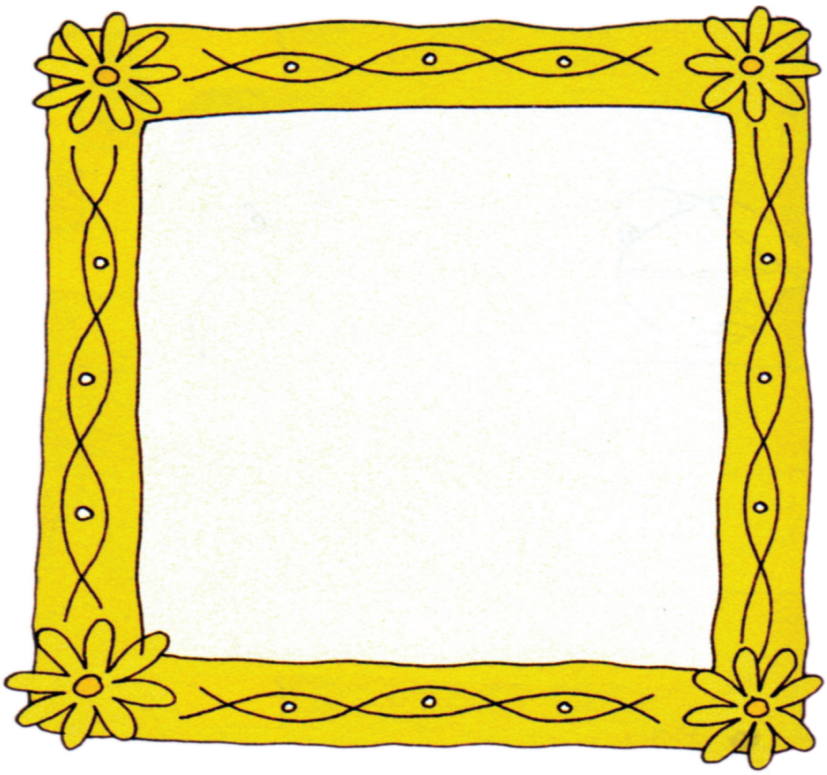

Match the objects to the number name.

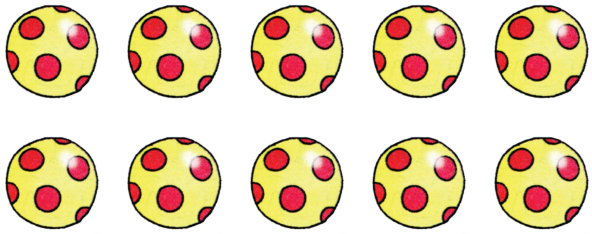

seven

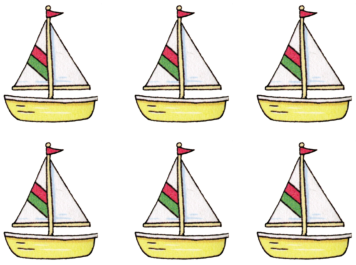

nine

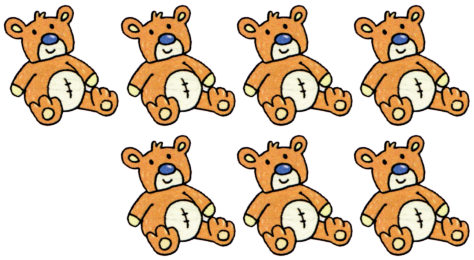

six

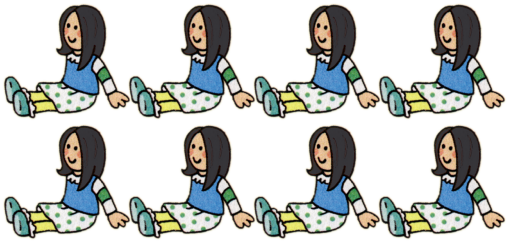

ten

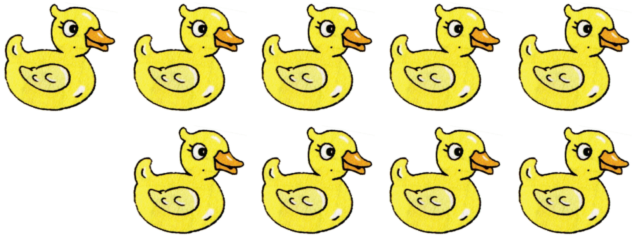

eight

Count and write the number name

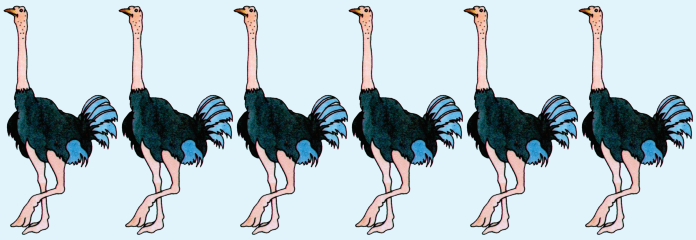

.....

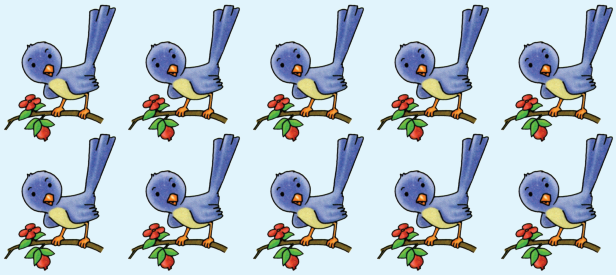

.....

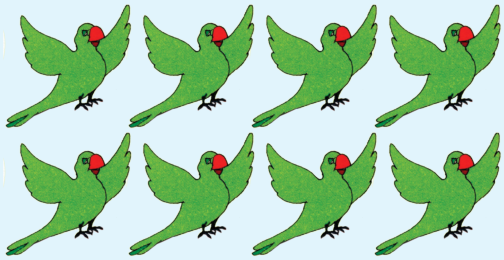

.....

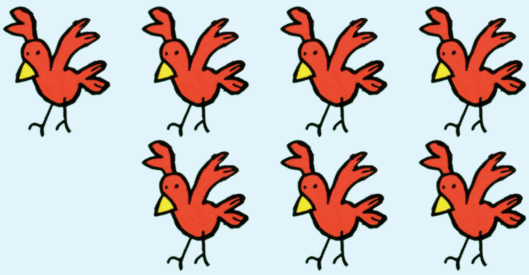

.....

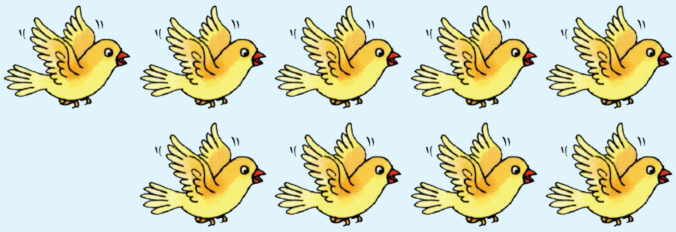

.....

Count the apples and write the number

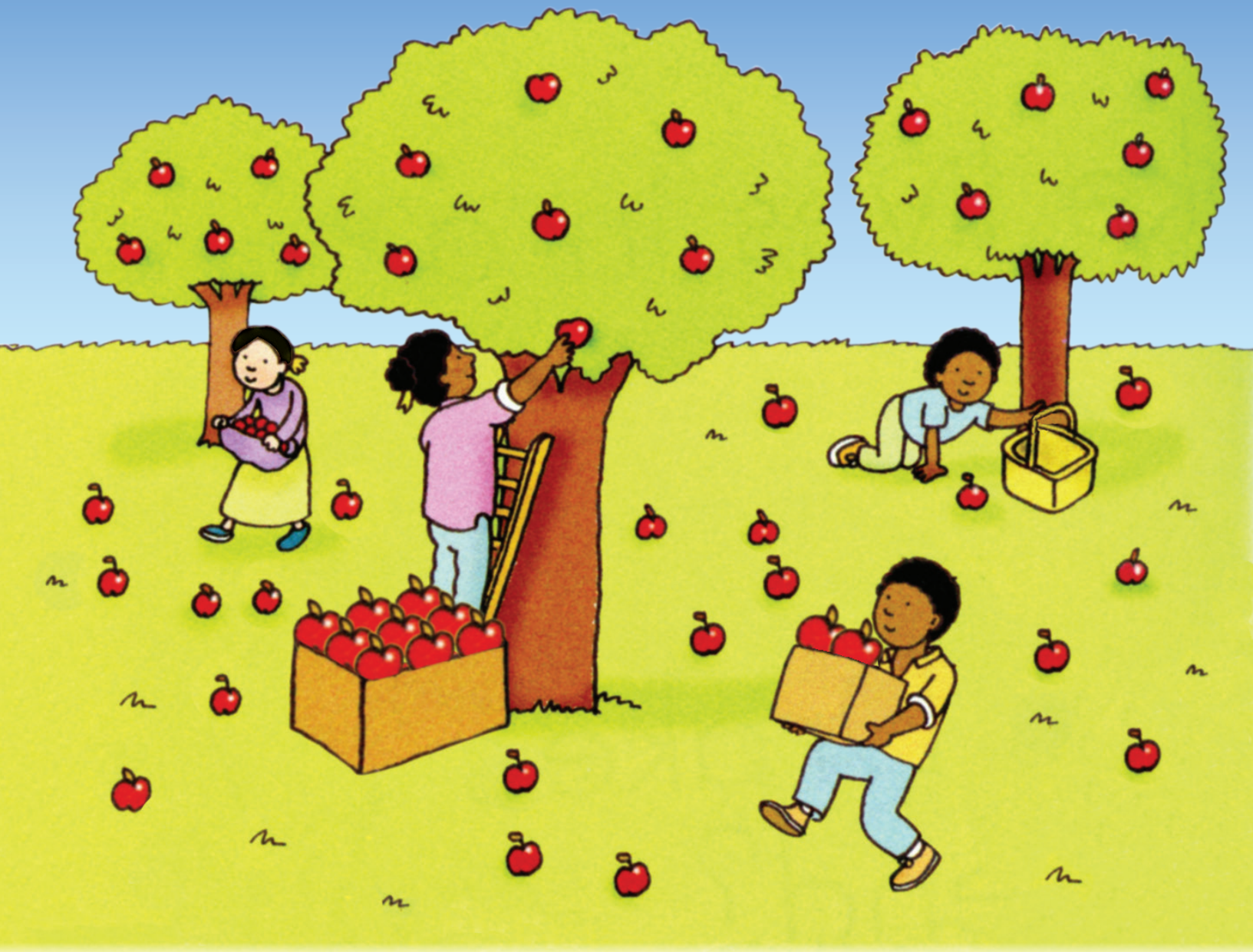

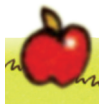

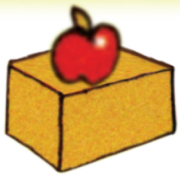

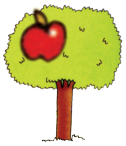

Crossword puzzle

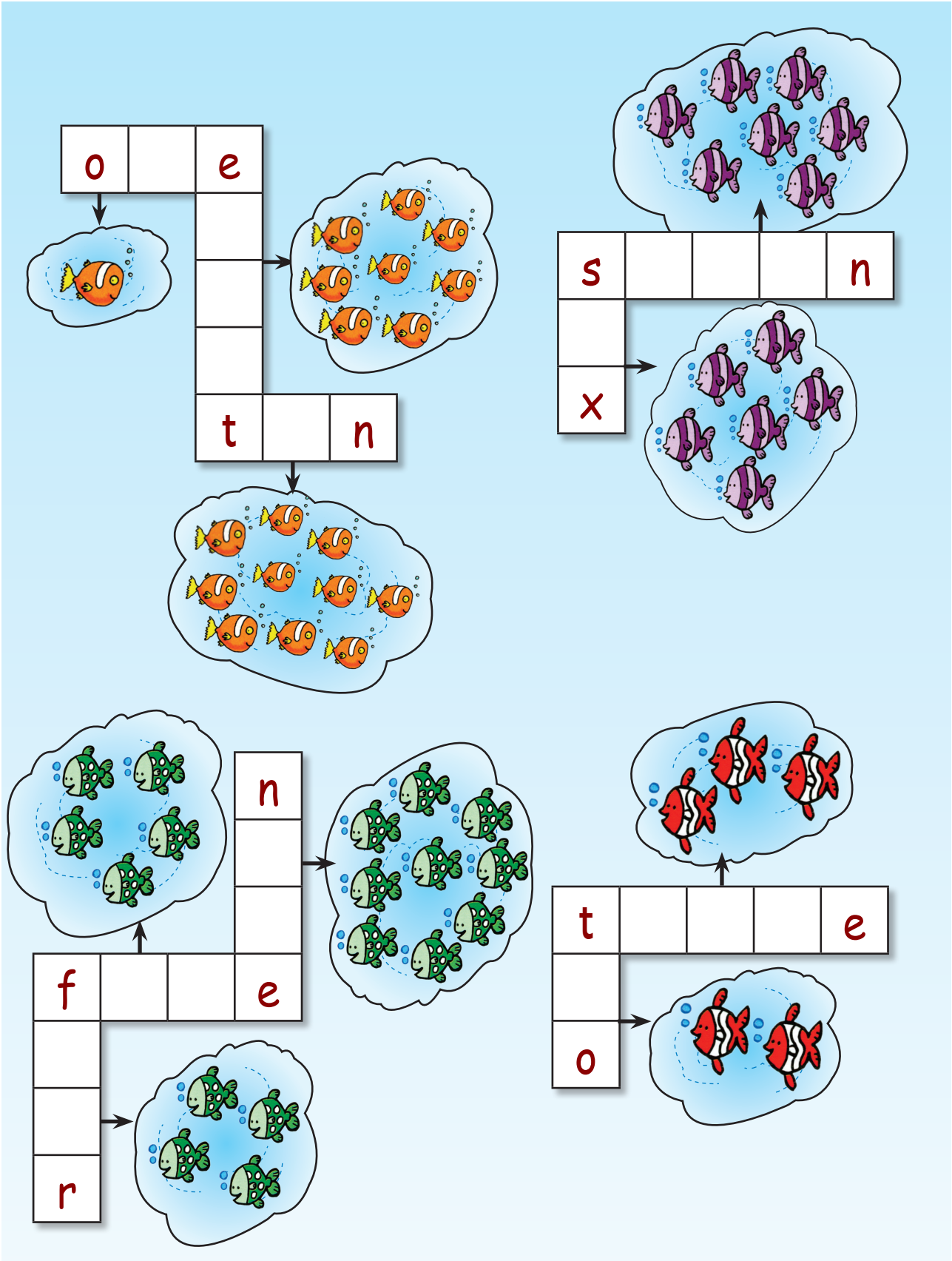

Number the pictures in order

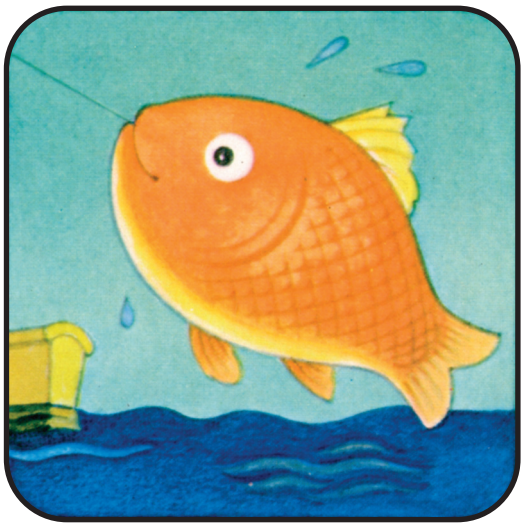

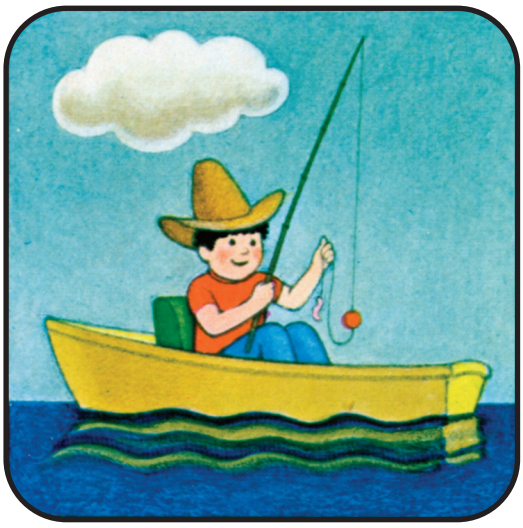

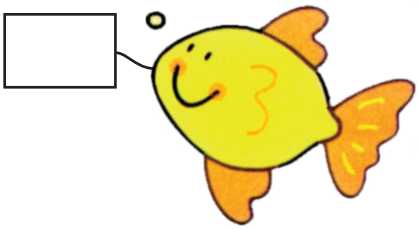

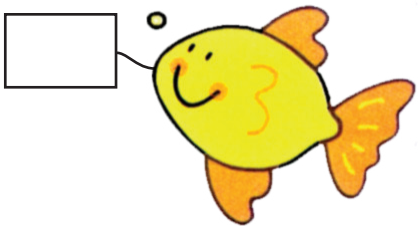

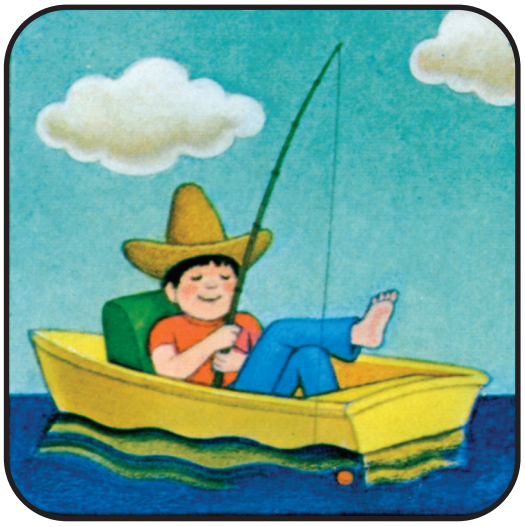

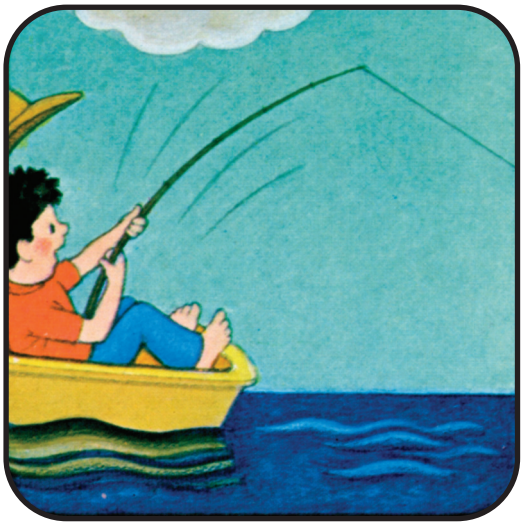

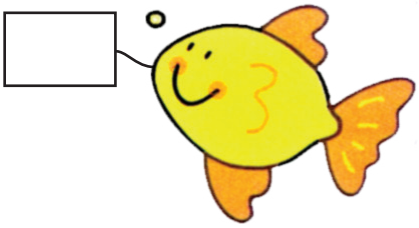

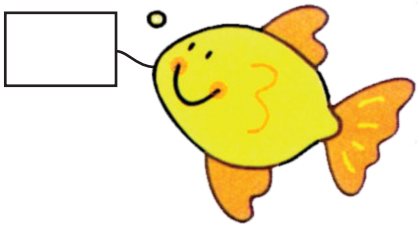

Number the pictures in order

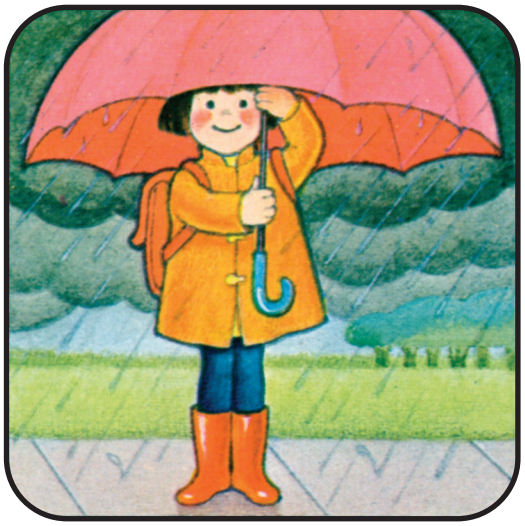

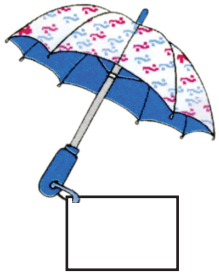

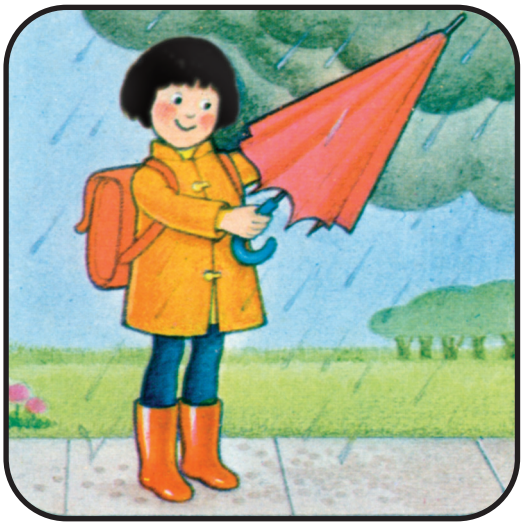

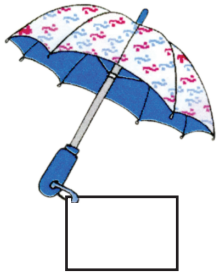

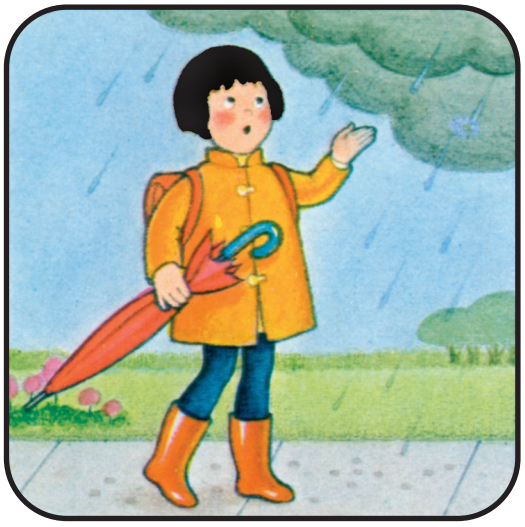

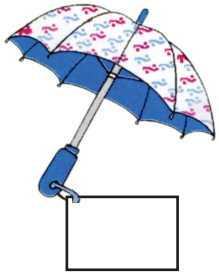

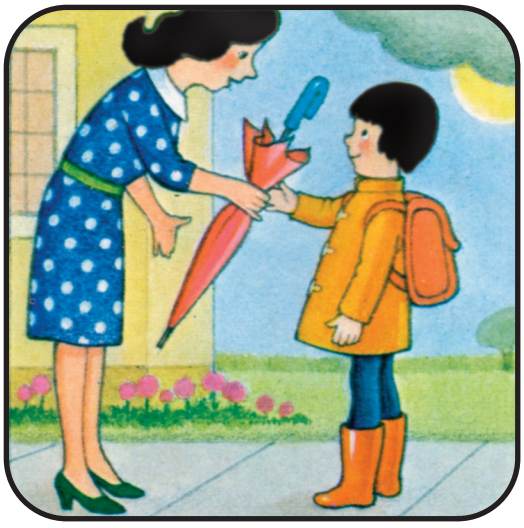

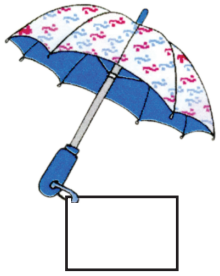

Number the pictures in order

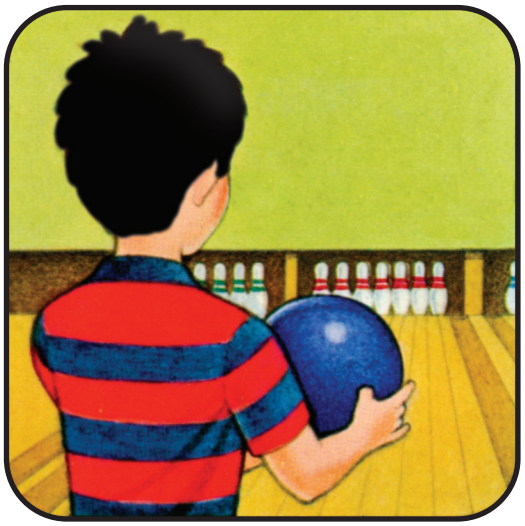

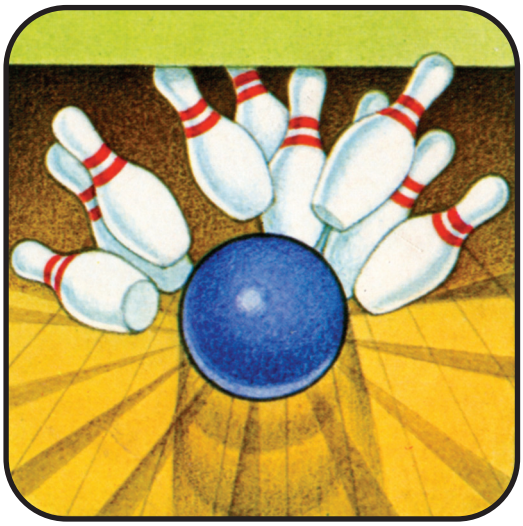

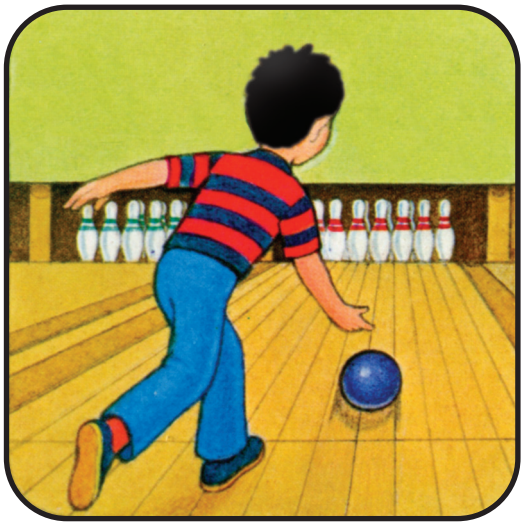

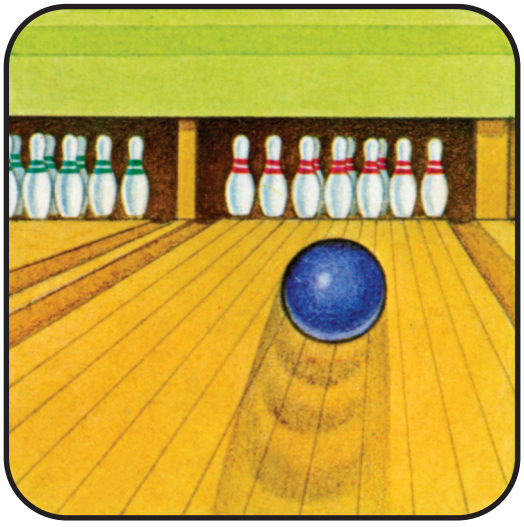

Skip count by 10's

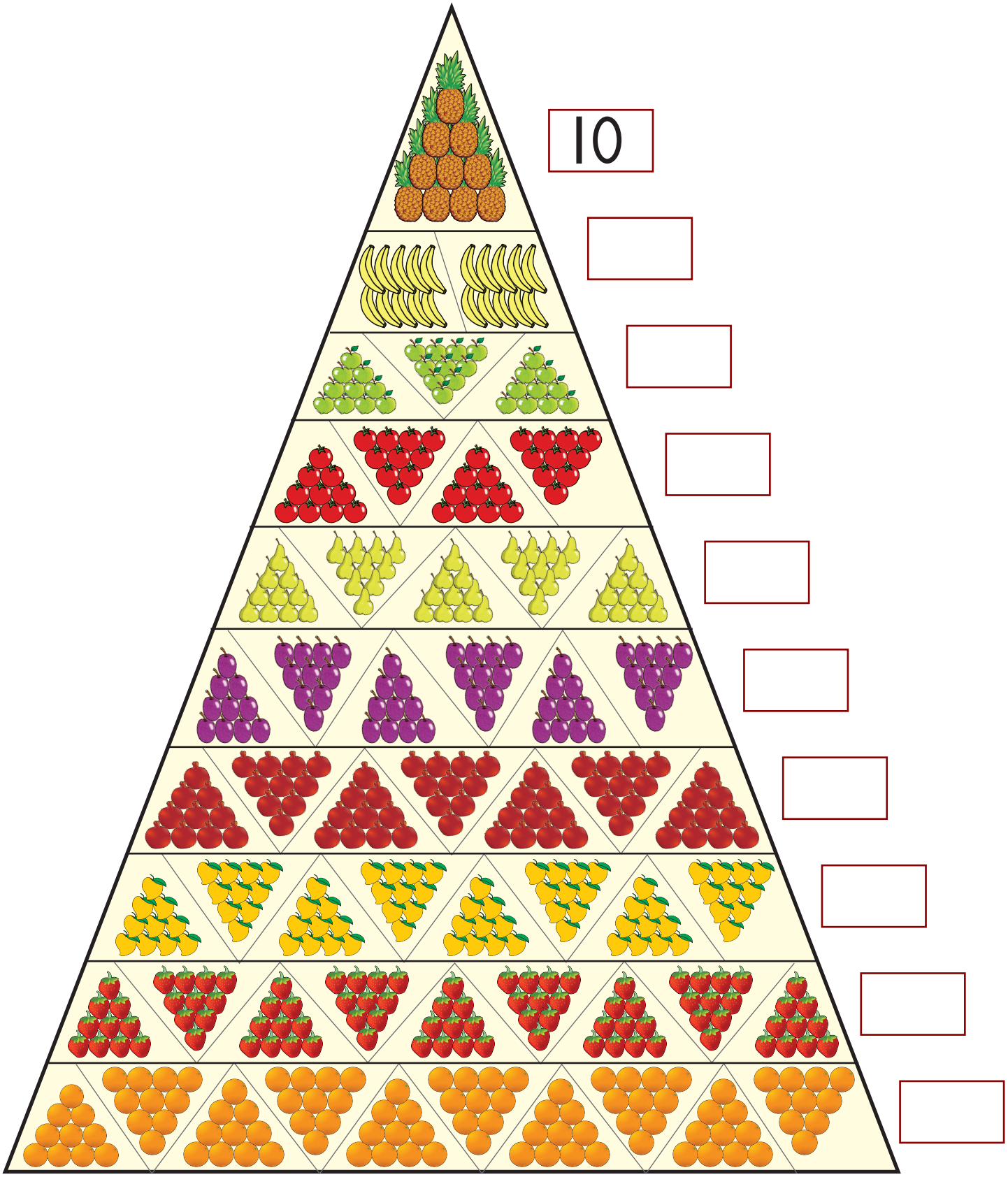

Fill in the numbers in ascending and descending order

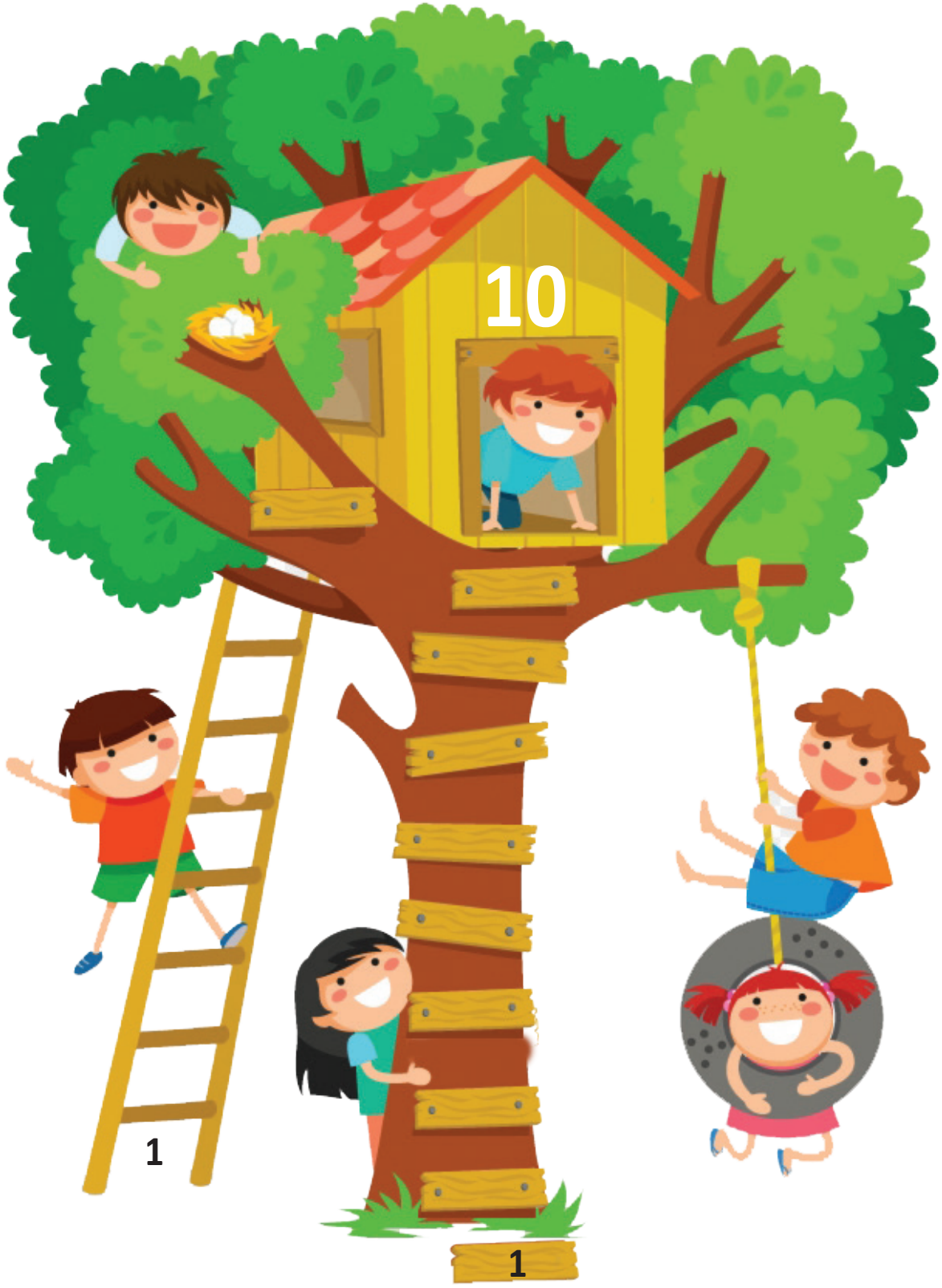

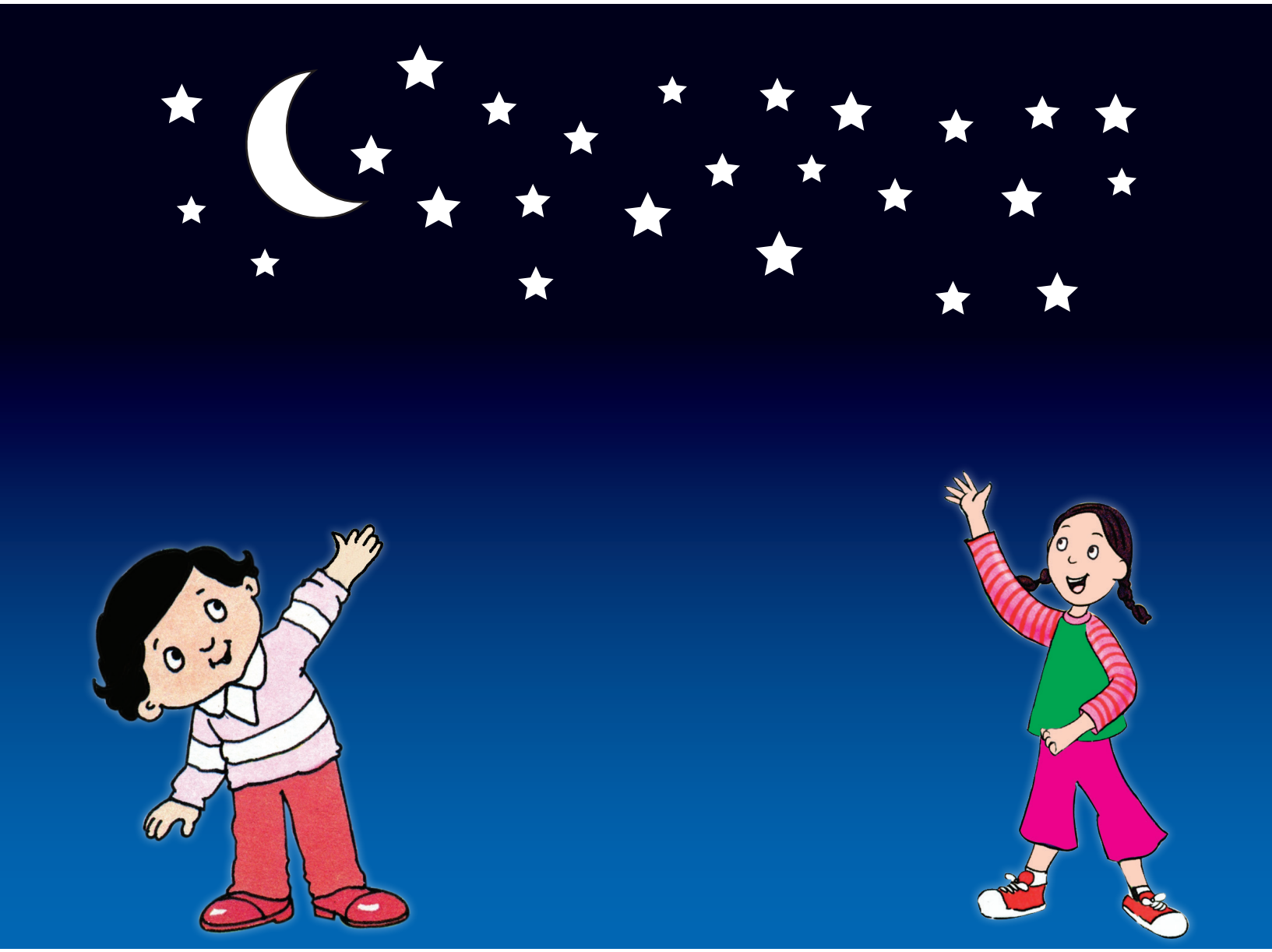

How many stars do you think you see in the sky? Don't count them just take a guess!
Write the number you guessed :

Now count the stars.

Write the number you counted :
Were you close?

Write the missing numbers 41 to 70

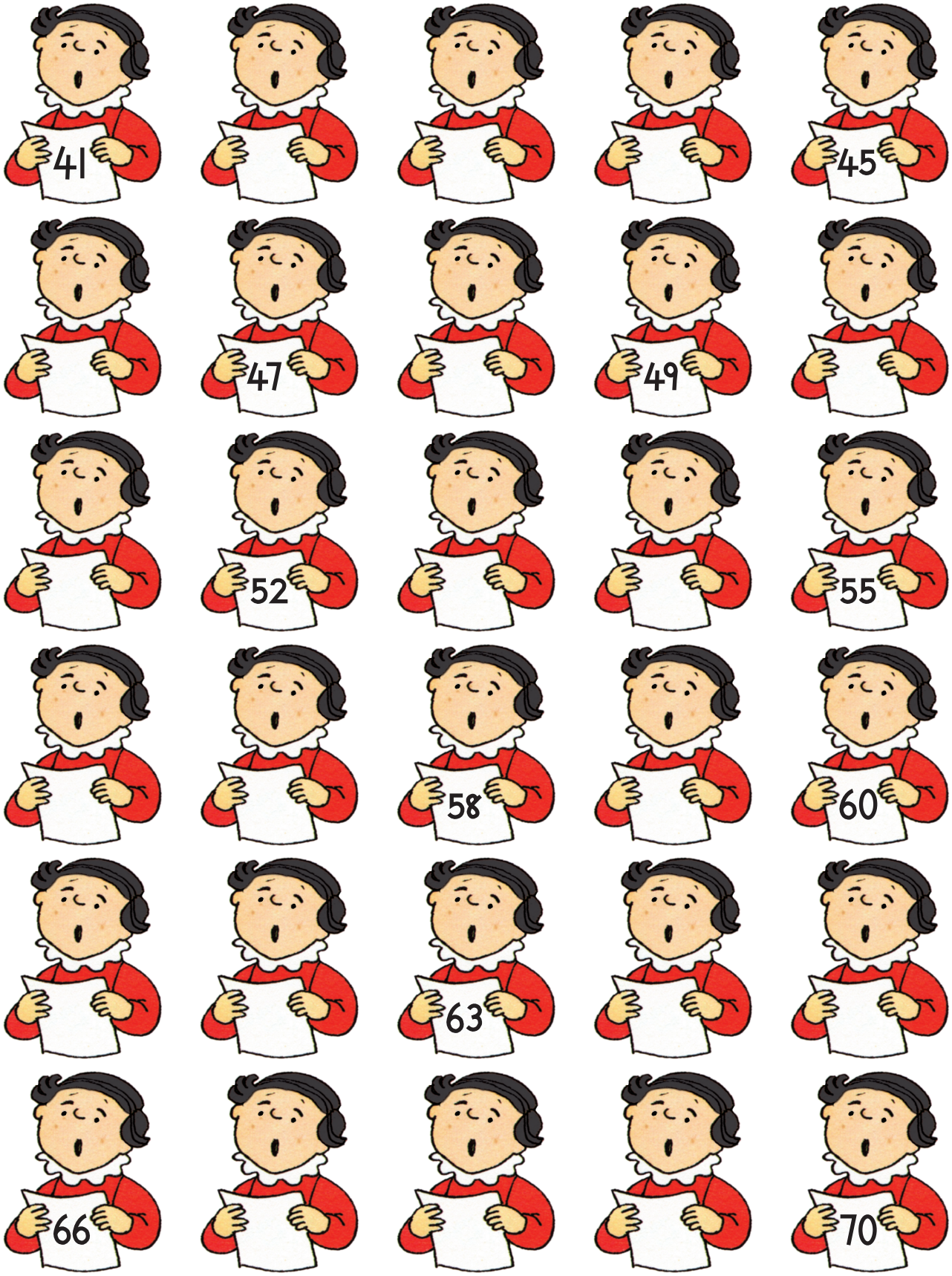

Write the missing numbers 71 to 100

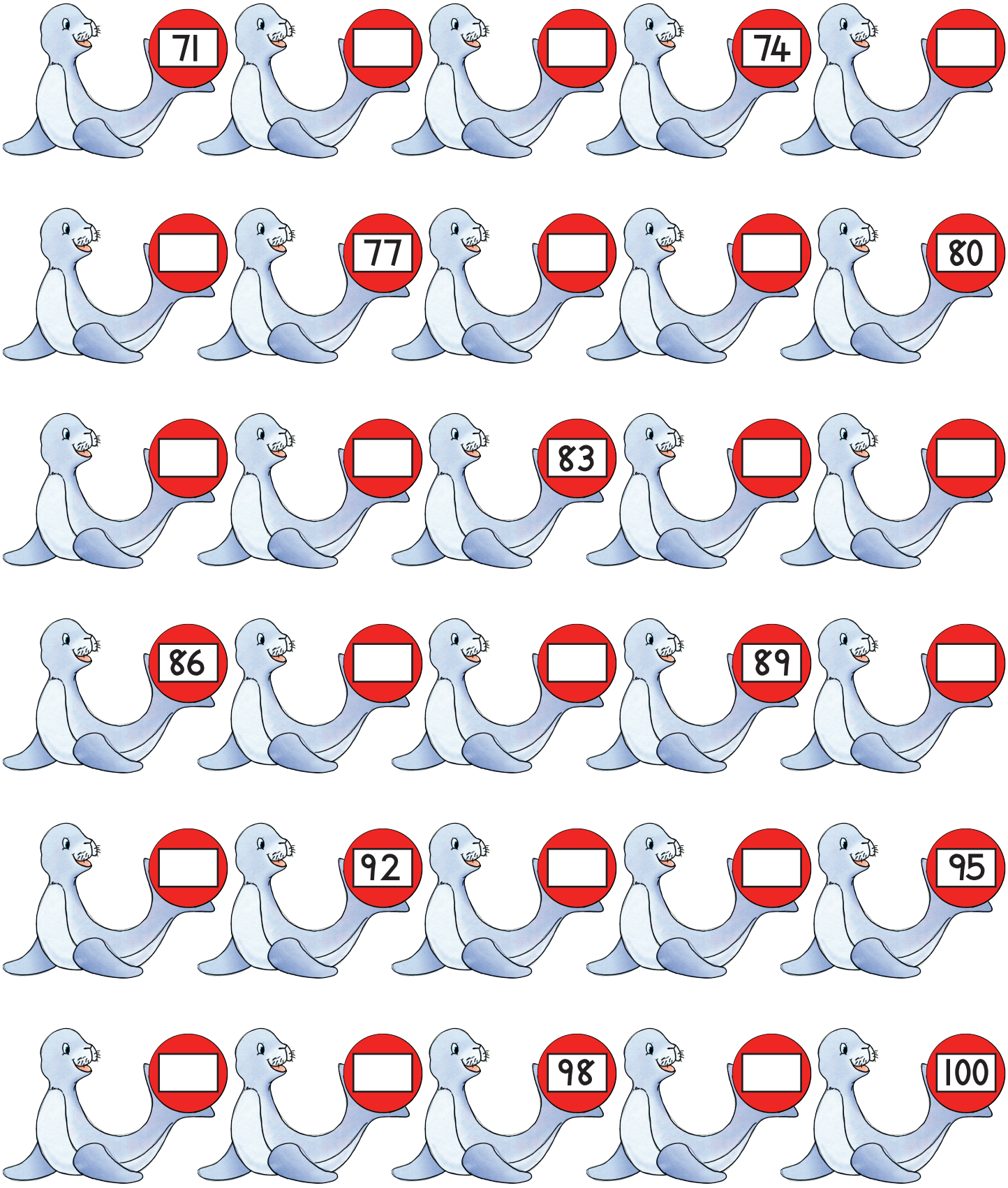

Write the missing numbers 1 to 100

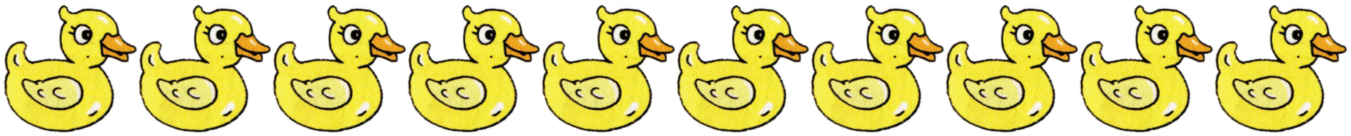

1						7			

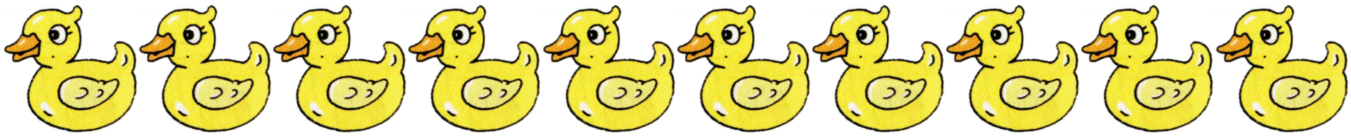

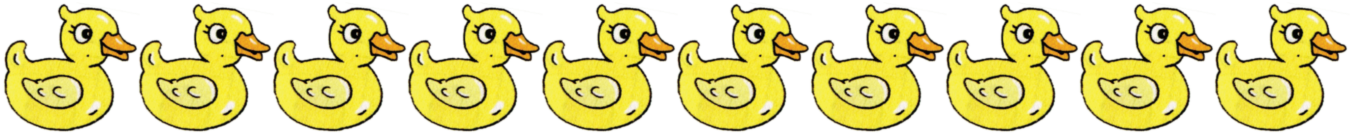

	12						18		

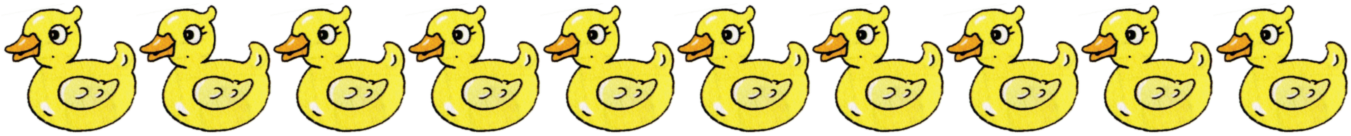

			24						30

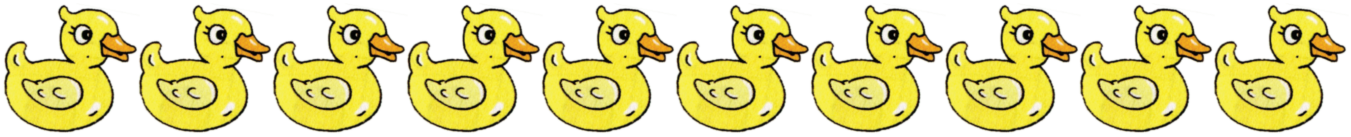

31					36				

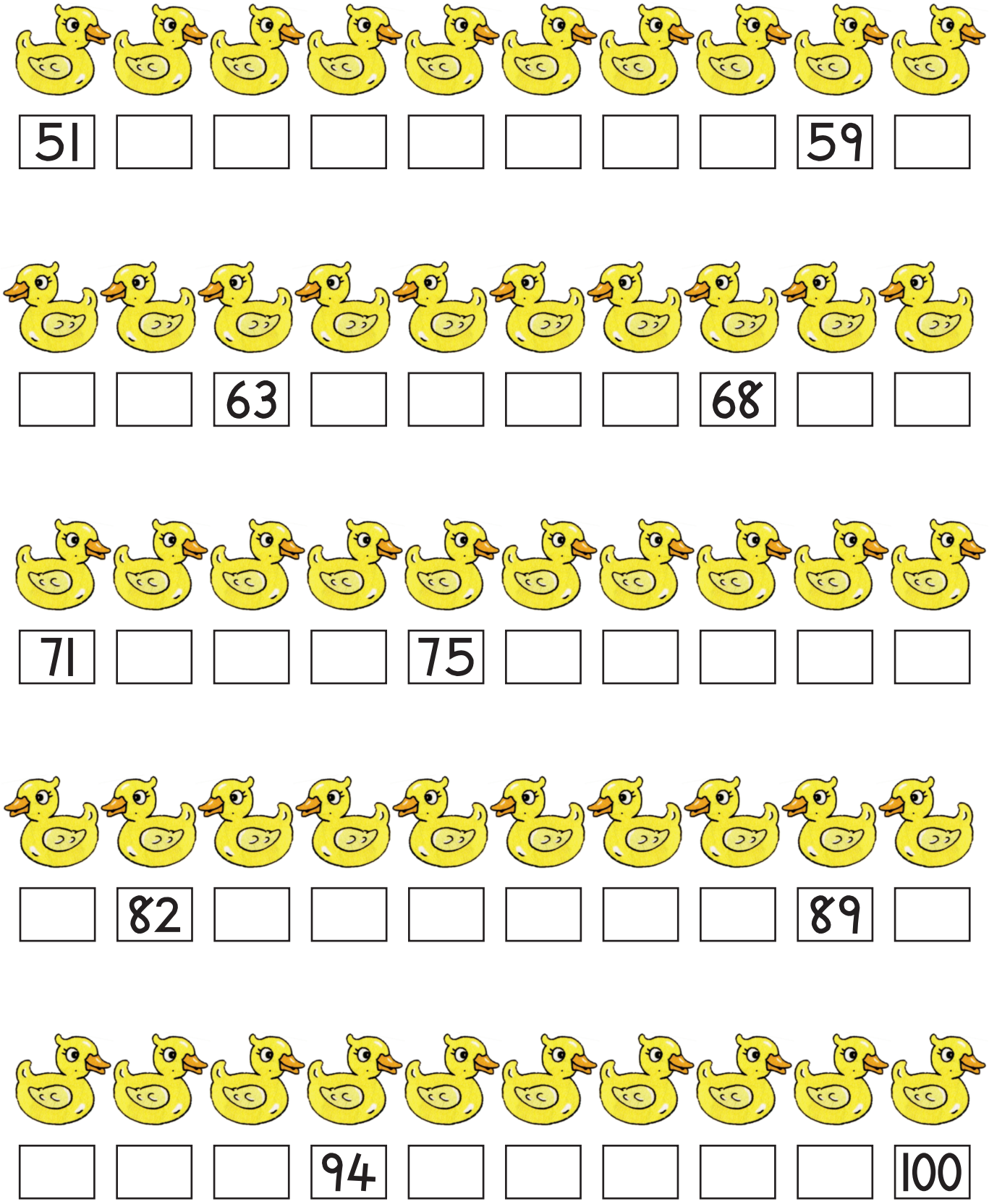

		43					48		

51
59
63
68
71
75
82
89
94
100

Help your grandfather to skip count by 5's

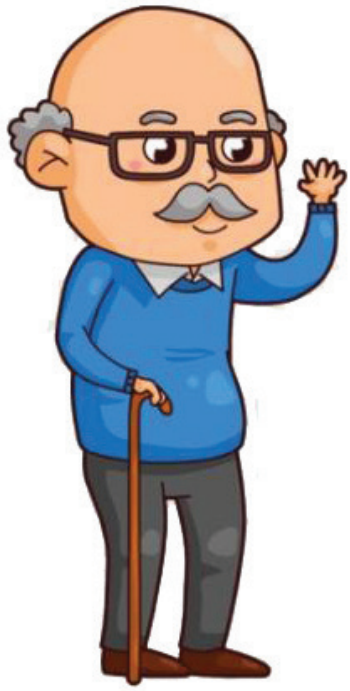

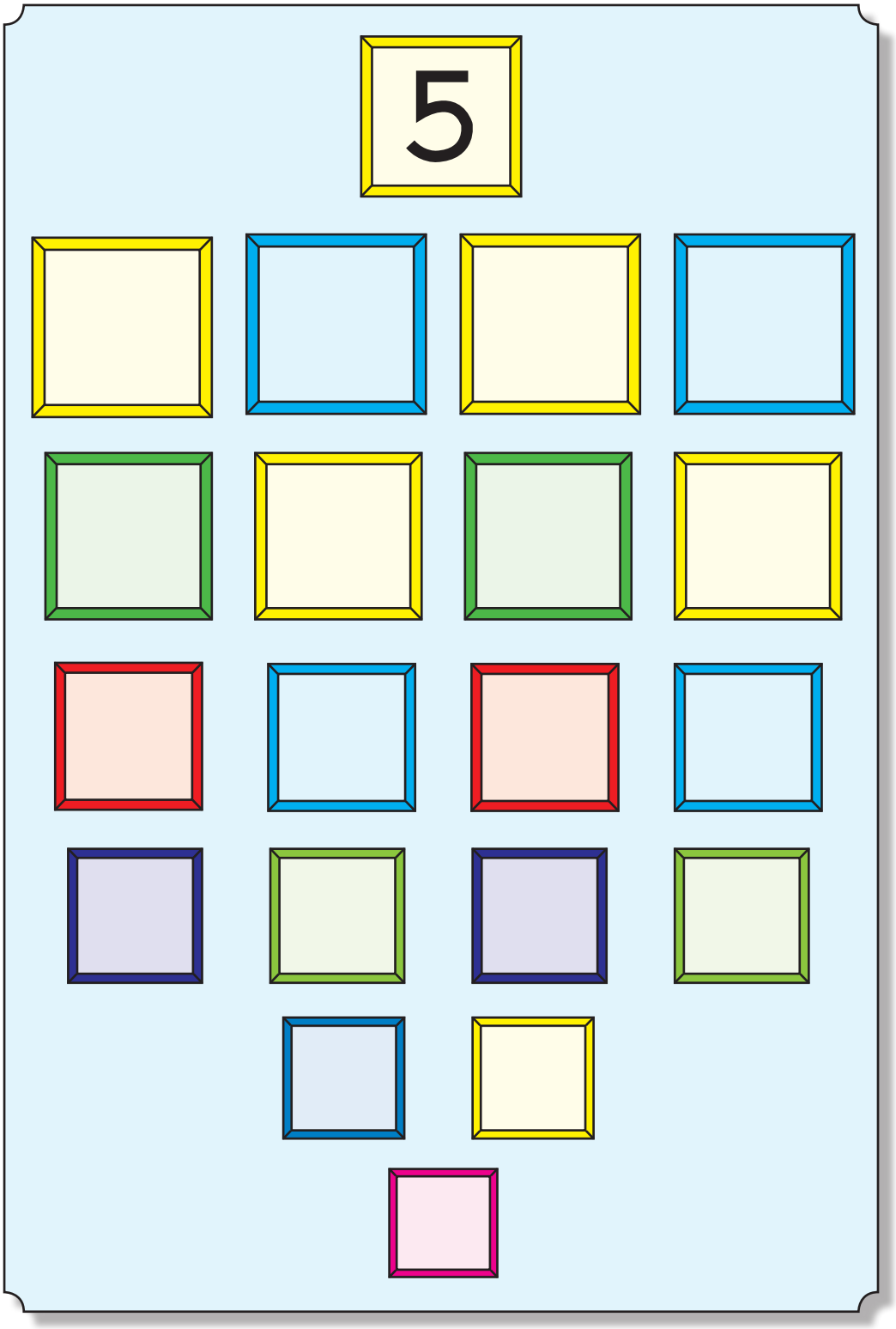

Give away the 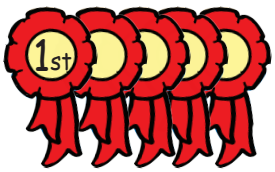 to the animals

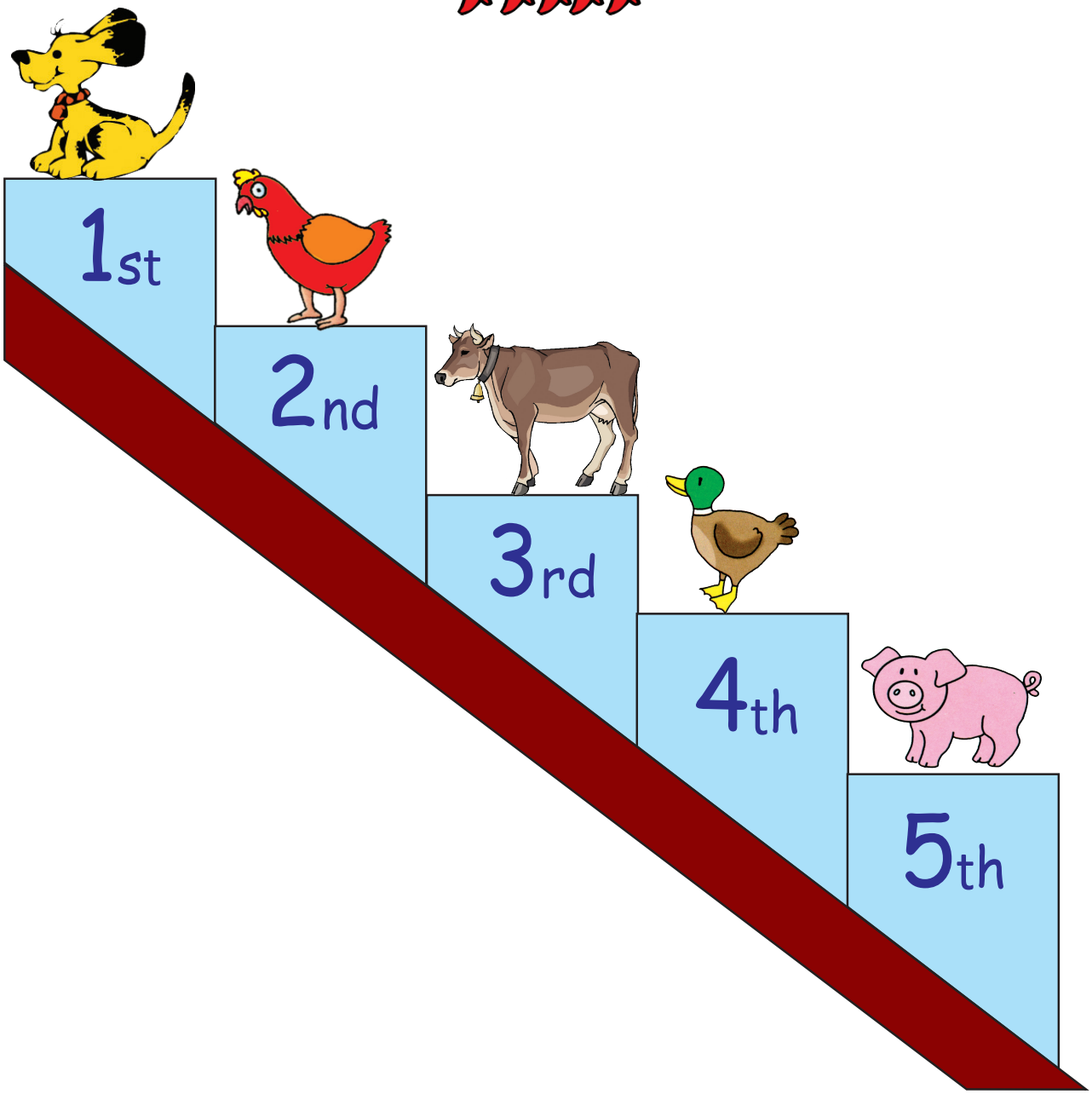

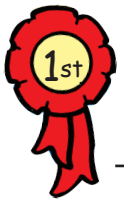

_____

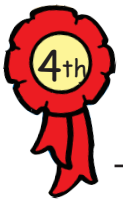

_____

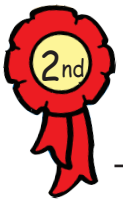

_____

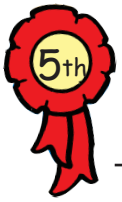

_____

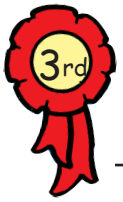

_____

Write the name of the prize winner in the correct order

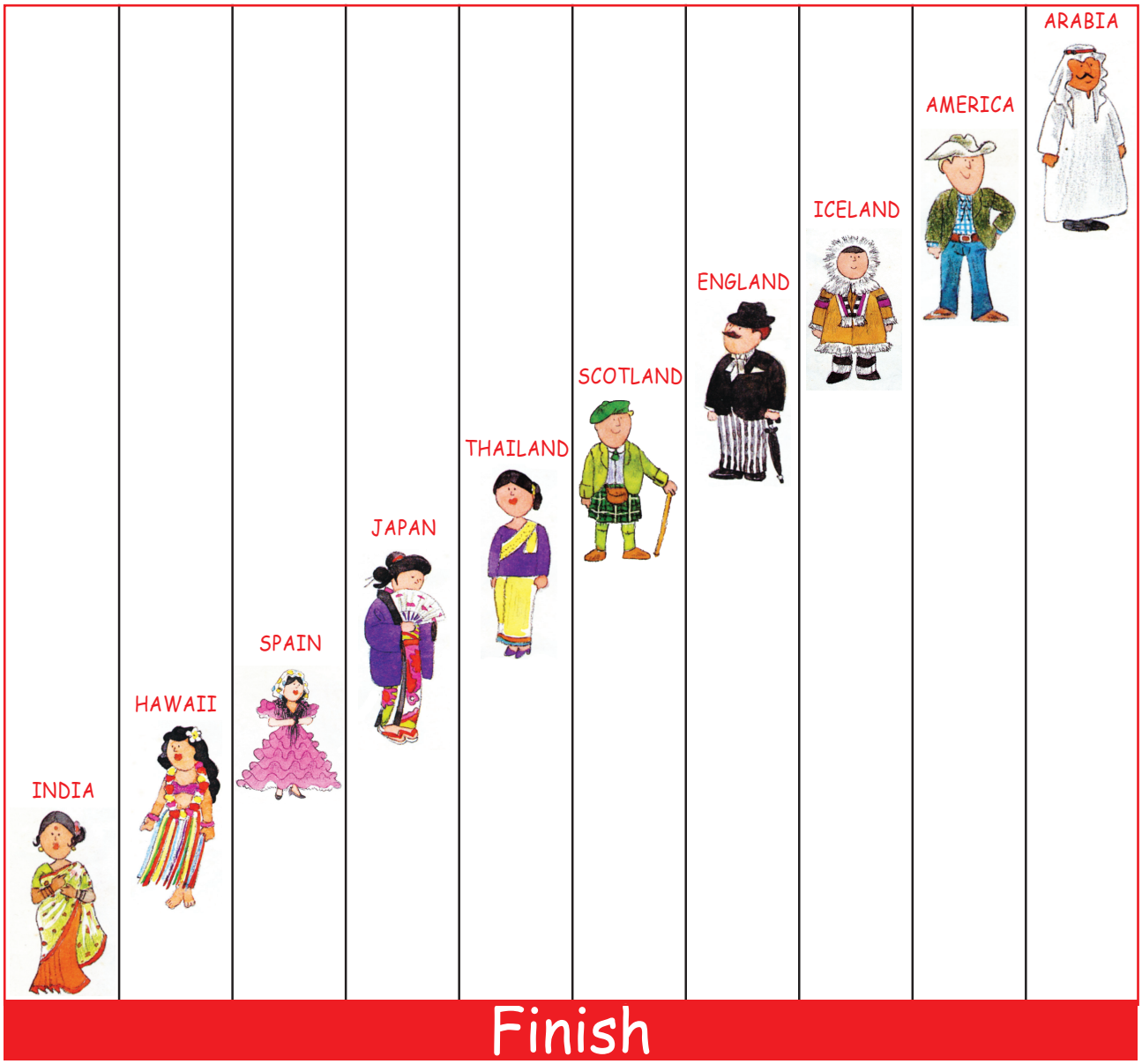

1st _____ 2nd _____ 3rd _____

4th _____ 5th _____ 6th _____

7th _____ 8th _____ 9th _____

10th _____

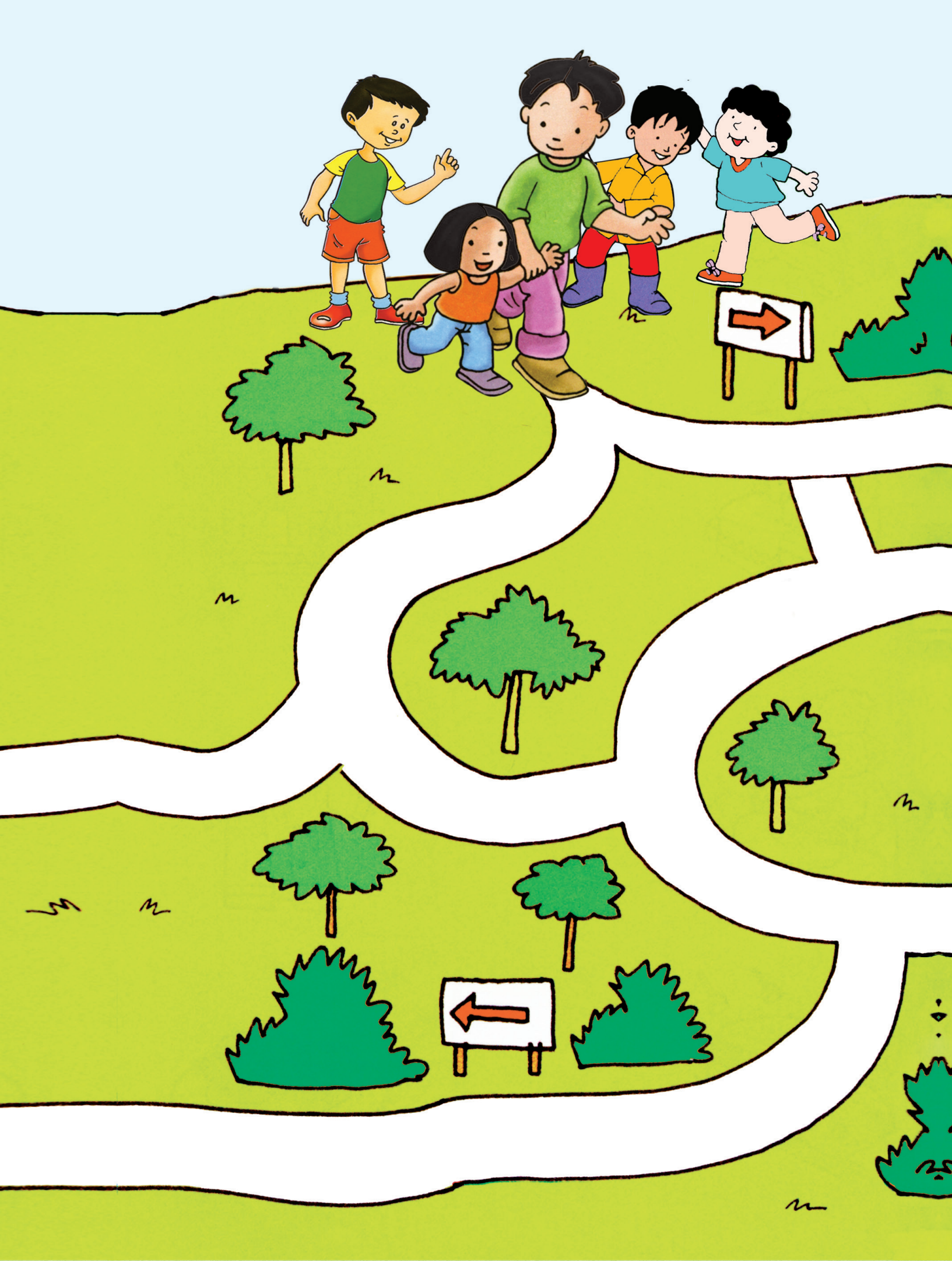

Help the children reach the toy store

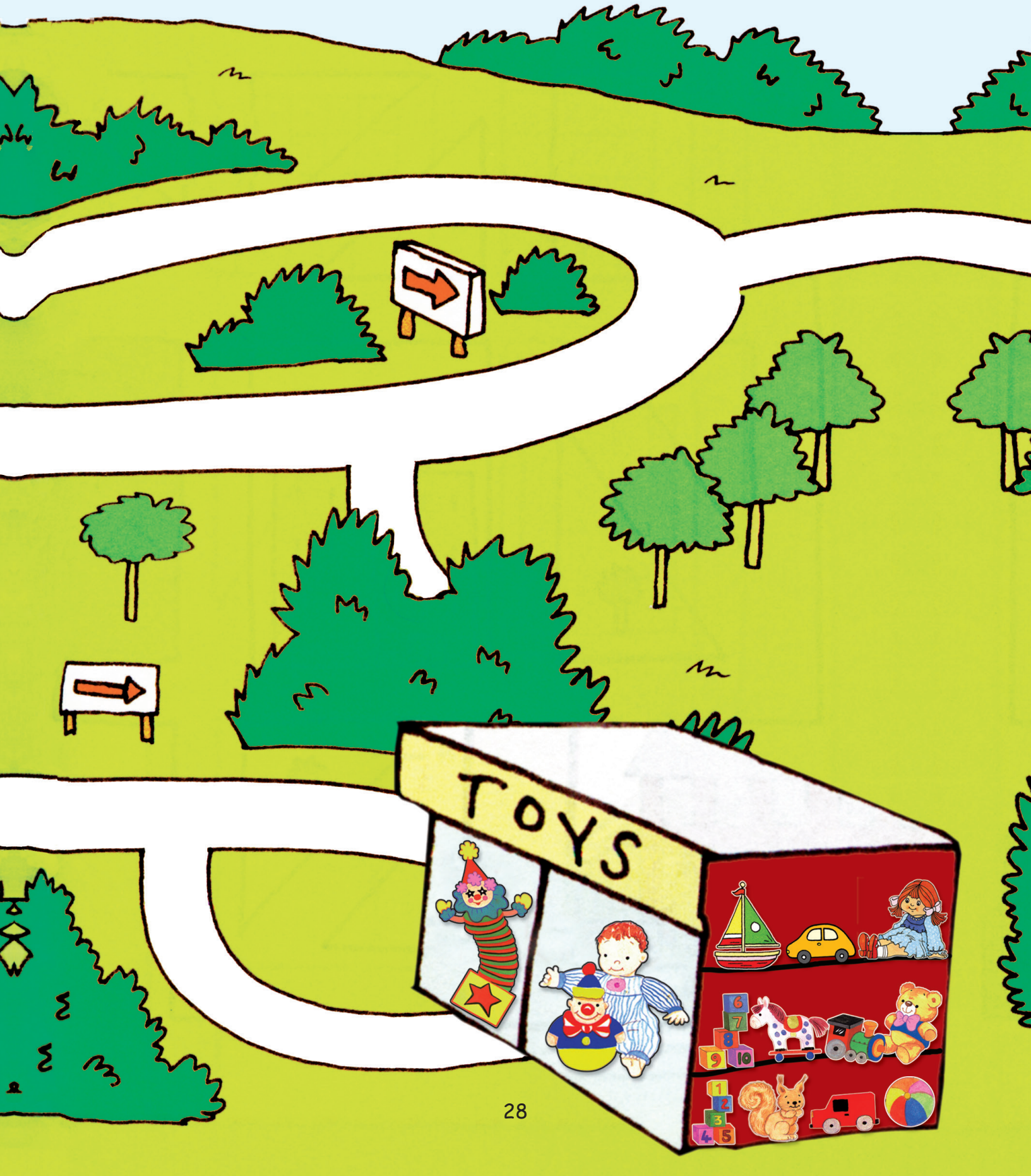

Addition

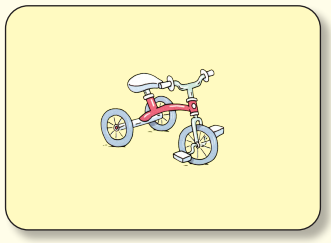
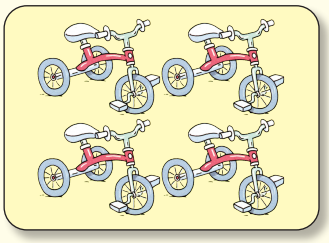

_____

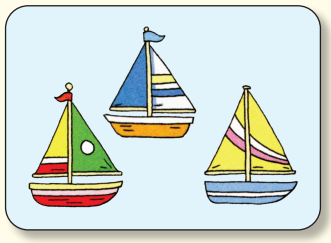
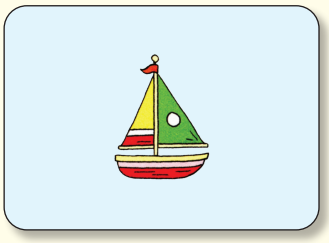

_____

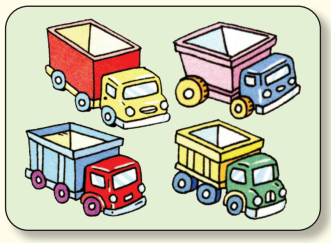
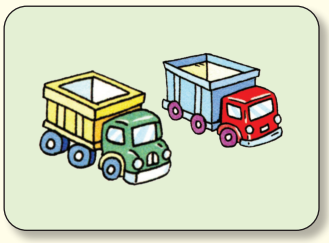

_____

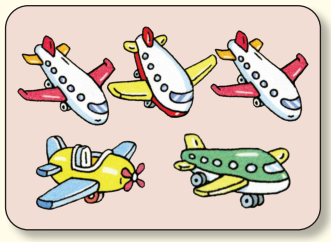
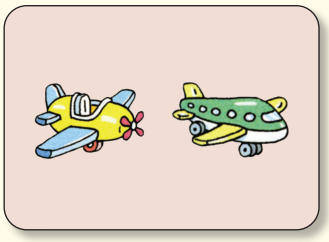

_____

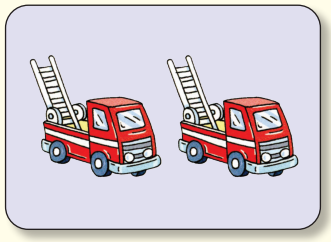
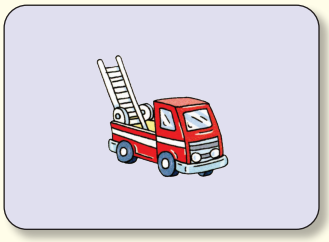

_____

Addition

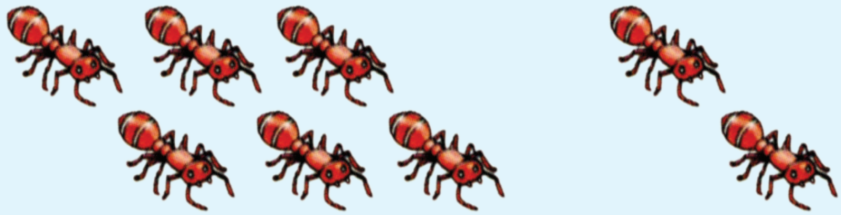

____ + ____ = ____

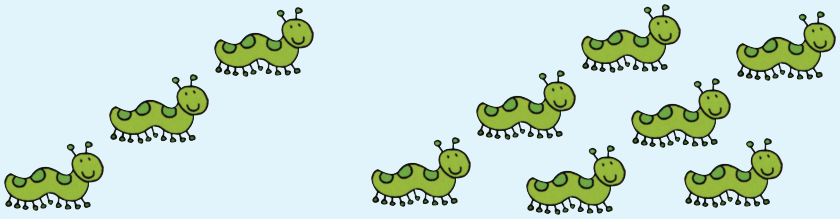

____ + ____ = ____

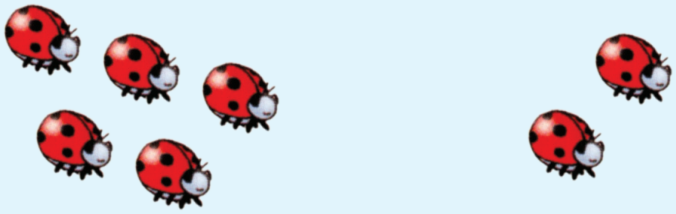

____ + ____ = ____

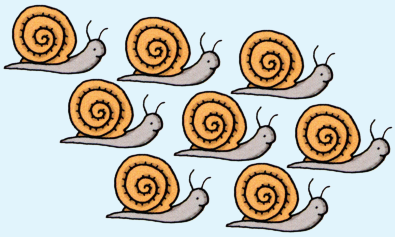

____ + ____ = ____

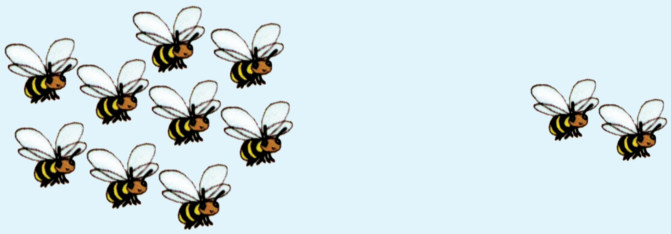

____ + ____ = ____

Addition

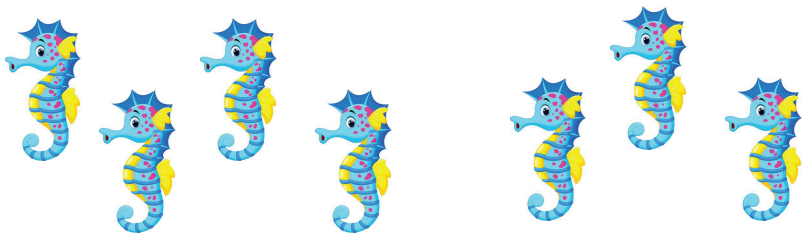

☐ + ☐ = ☐

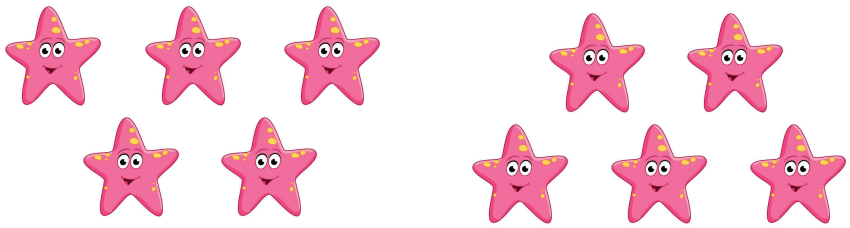

☐ + ☐ = ☐

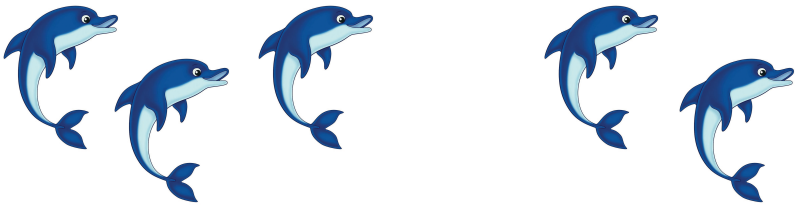

☐ + ☐ = ☐

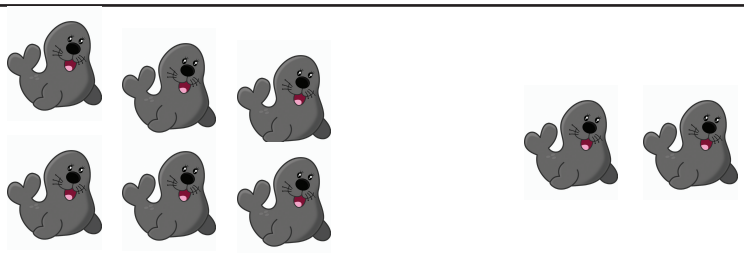

☐ + ☐ = ☐

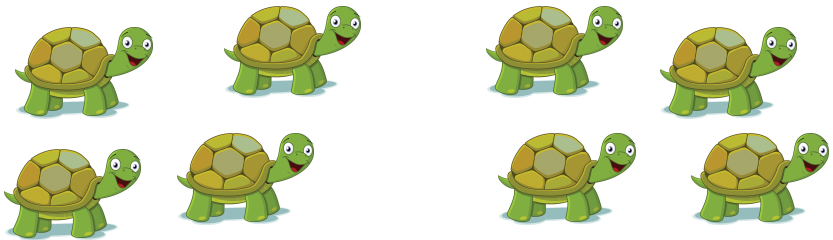

☐ + ☐ = ☐

Add

1	+	3	=	
2	+	1	=	
5	+	2	=	
2	+	0	=	
4	+	1	=	
5	+	1	=	
1	+	0	=	
8	+	1	=	
5	+	5	=	
4	+	4	=	

Add

2	+	4	=	
0	+	0	=	
4	+	0	=	
3	+	4	=	
6	+	2	=	
3	+	0	=	
2	+	3	=	
1	+	1	=	
9	+	0	=	
10	+	0	=	

Add

1 + 3 _____	2 + 0 _____
3 + 2 _____	2 + 1 _____
4 + 2 _____	1 + 0 _____
0 + 0 _____	4 + 3 _____

Add

4 + 2 _____	5 + 0 _____	3 + 1 _____
5 + 4 _____	1 + 5 _____	2 + 3 _____
6 + 2 _____	5 + 2 _____	7 + 4 _____
7 + 5 _____	8 + 1 _____	9 + 1 _____
1 + 0 _____	2 + 0 _____	3 + 0 _____
3 + 3 _____	2 + 2 _____	4 + 4 _____

Add

5 + 5 =	6 + 3 =	7 + 1 =
8 + 5 =	9 + 3 =	6 + 5 =
5 + 0 =	6 + 2 =	4 + 3 =
8 + 2 =	4 + 1 =	5 + 2 =
9 + 0 =	6 + 0 =	0 + 5 =
2 + 3 =	2 + 2 =	8 + 1 =